Name: _____ Date _____

Spatial Visualization Practice Quiz

Instructions: This quiz is designed to find out how well you are able to visualize the rotation of three-dimensional objects. For each problem below, circle the correct answer: A, B or C. There are 12 questions and the duration of the quiz is 12 minutes.

1.

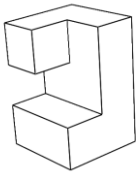

is rotated to ➔

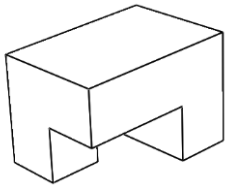

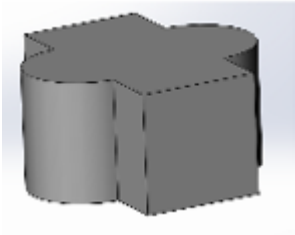

is rotated to:

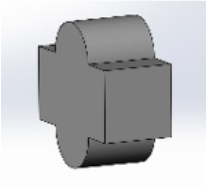

A

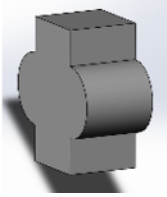

B

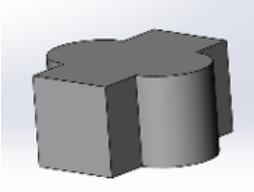

C

2.

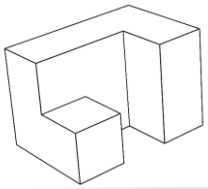

is rotated to ➔

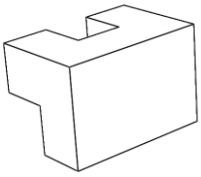

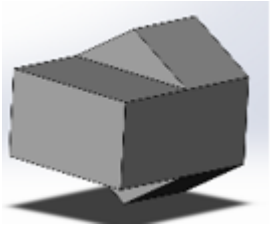

is rotated to:

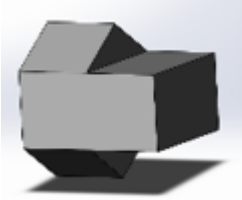

A

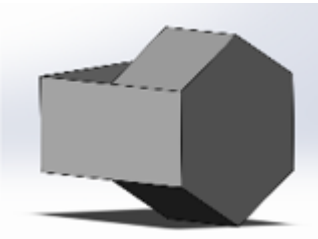

B

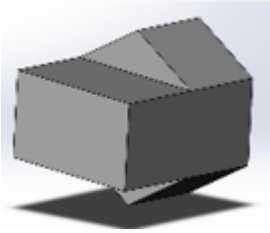

C

TeachEngineering.org – Free STEM Curriculum for K-12

Name: _____ Date _____

3. 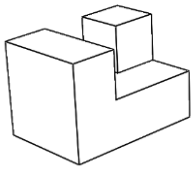 is rotated to ➔ 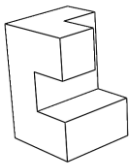

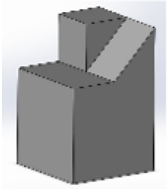 is rotated to:

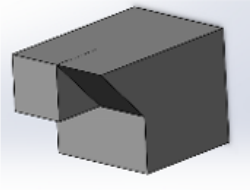

A

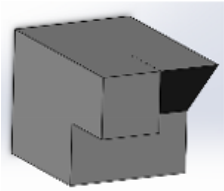

B

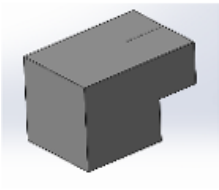

C

4. 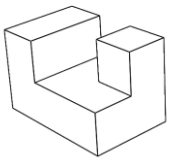 is rotated to ➔ 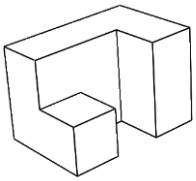

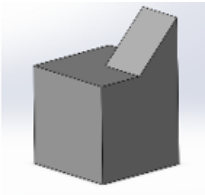 is rotated to:

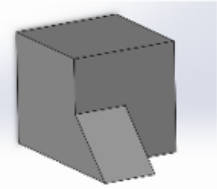

A

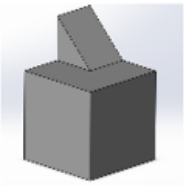

B

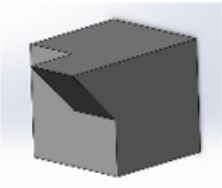

C

TeachEngineering.org – Free STEM Curriculum for K-12

Name: _____ Date _____

5. 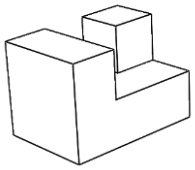 is rotated to ➔ 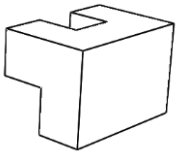

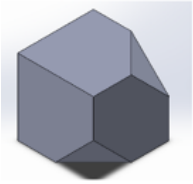 is rotated to:

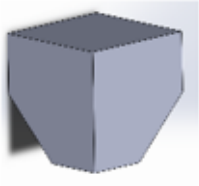

A

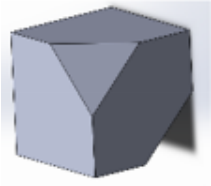

B

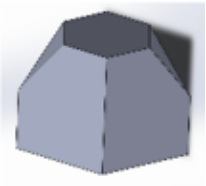

C

6. 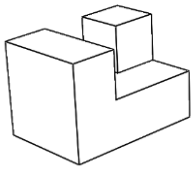 is rotated to ➔ 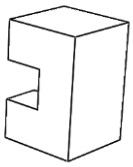

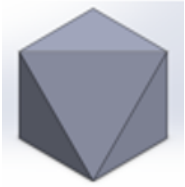 is rotated to:

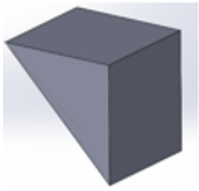

A

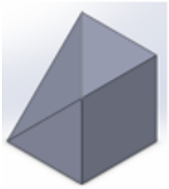

B

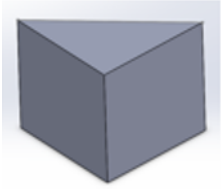

C

TeachEngineering.org – Free STEM Curriculum for K-12

Name: _____ Date _____

7. 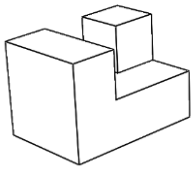 is rotated to ➔ 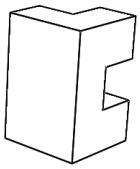

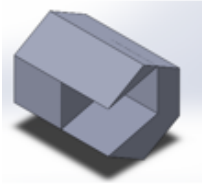 is rotated to:

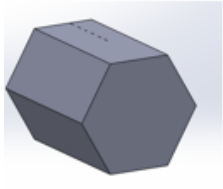

A

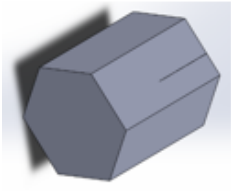

B

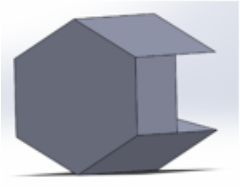

C

8. 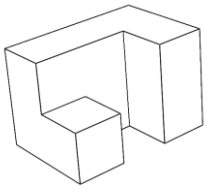 is rotated to ➔ 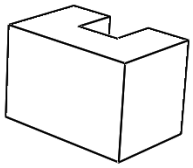

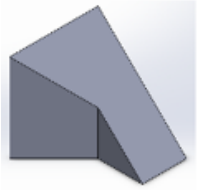 is rotated to:

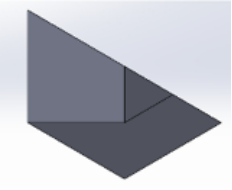

A

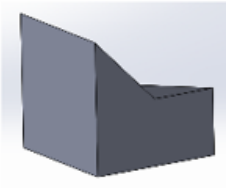

B

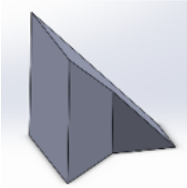

C

TeachEngineering.org – Free STEM Curriculum for K-12

Name: _____ Date _____

9.

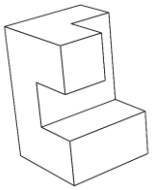

is rotated to ➔

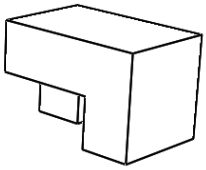

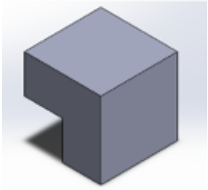

is rotated to:

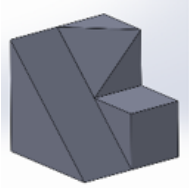

A

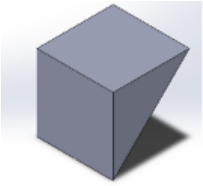

B

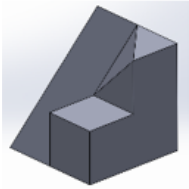

C

10.

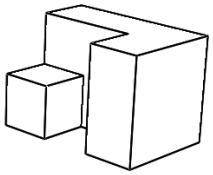

is rotated to ➔

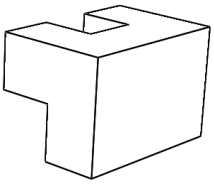

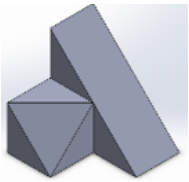

is rotated to:

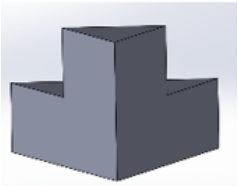

A

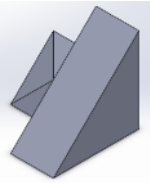

B

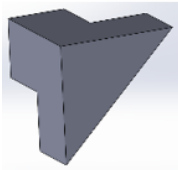

C

TeachEngineering.org – Free STEM Curriculum for K-12

Name: _____ Date _____

11. 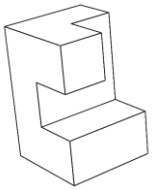 is rotated to ➔ 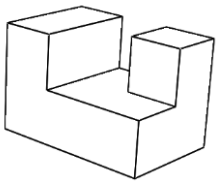

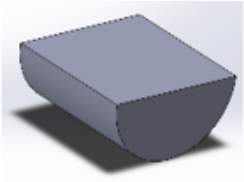 is rotated to:

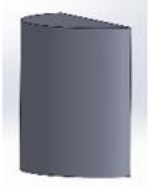

A

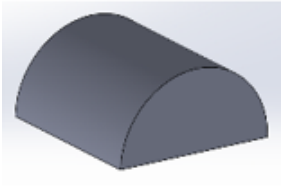

B

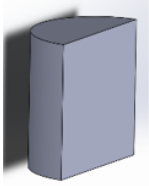

C

12. 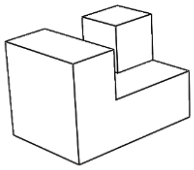 is rotated to ➔ 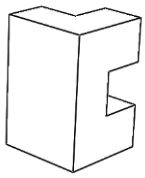

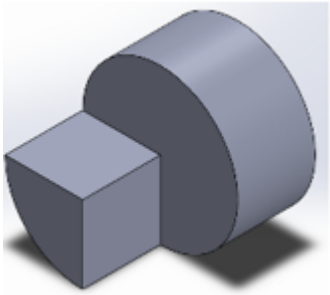 is rotated to:

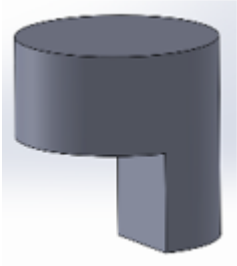

A

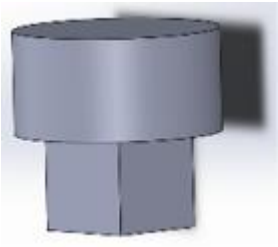

B

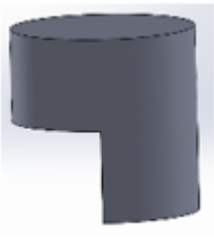

C

TeachEngineering.org – Free STEM Curriculum for K-12