Spatial Visualization

Let’s Learn about Spatial Vis!

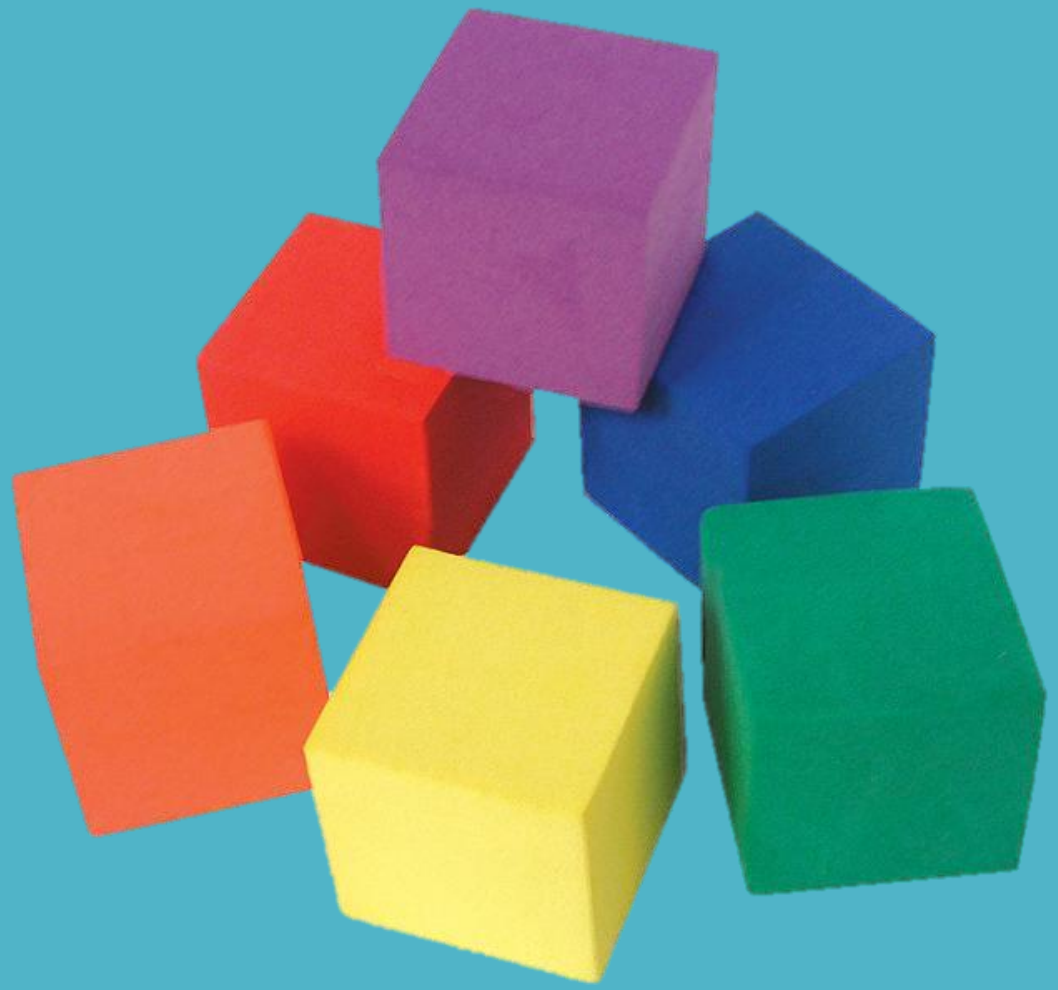

TeachEngineering.org – Free STEM Curriculum for K-12

Example spatial visualization quiz question

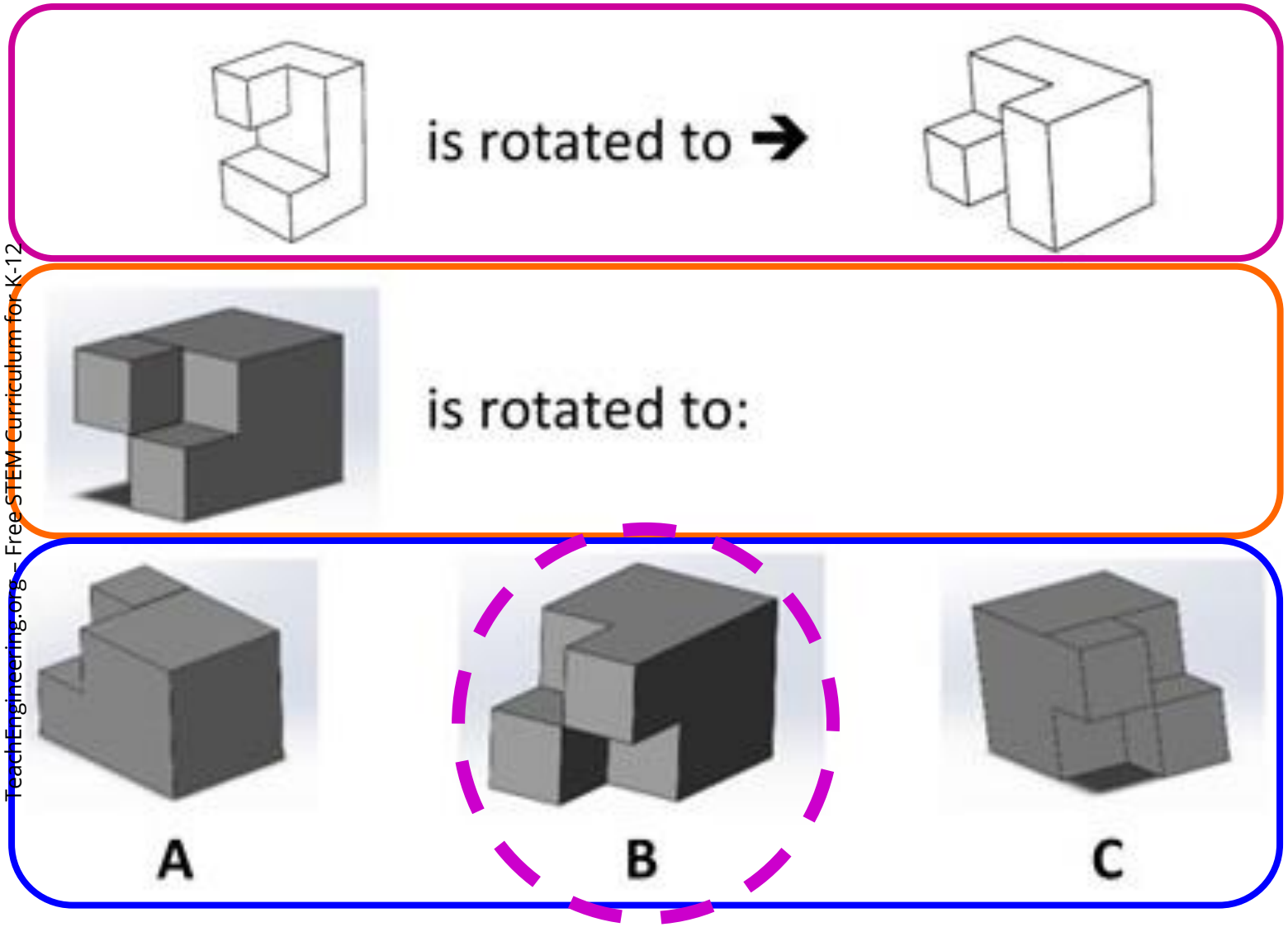

1. Imagine rotating the top left (white) shape to look like the top right shape
2. Then imagine rotating the middle (gray) shape the same way
3. How would it look? Pick from the three choices provided

What is the correct answer?

TeachEngineering.org – Free STEM Curriculum for K-12

ACTIVITY 1:

Connect the Dots: Isometric Drawings and Coded Plans

TeachEngineering.org – Free STEM Curriculum for K-12

Depicting a 3-D Cube

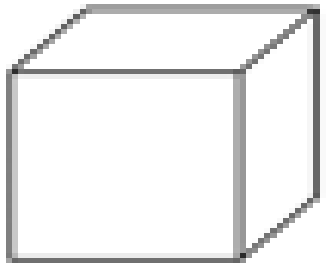

Isometric view of a cube ↙

Non-isometric view of a cube ↘

- Corner angles are not equal
- Sides have different areas

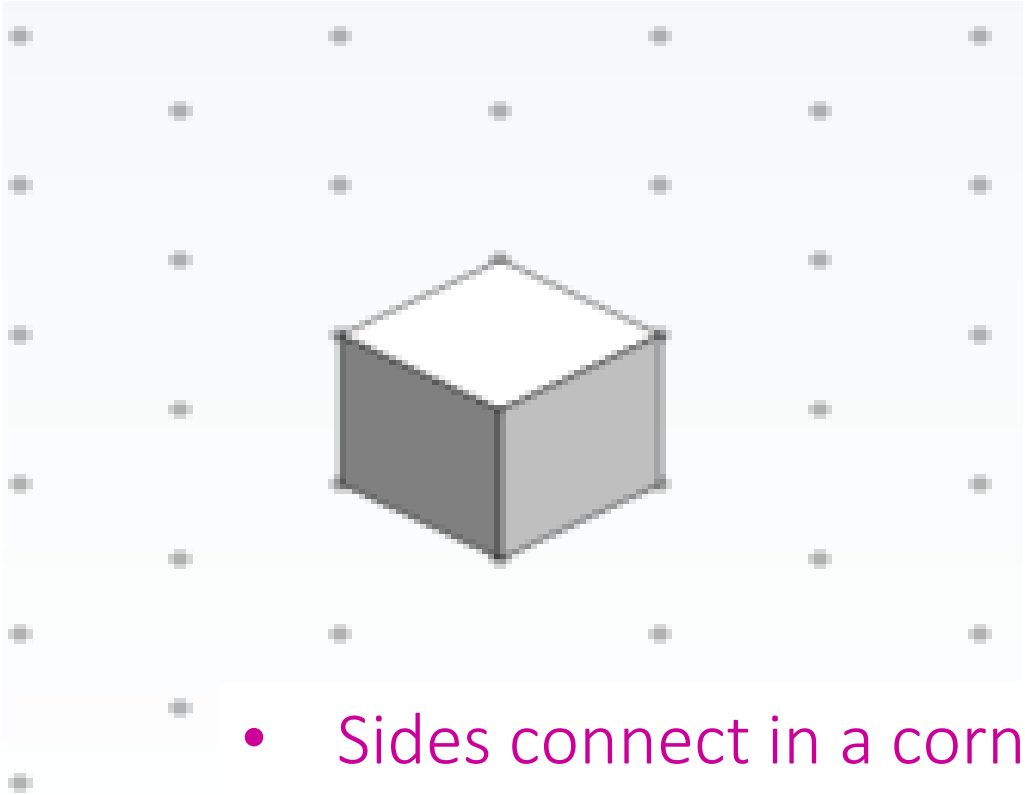

- Sides connect in a corner
- All corner angles are equal (120°)
- Sides are the same size
- Shown on triangle-dot paper

TeachEngineering.org – Free STEM Curriculum for K-12

Isometric Drawing Example

Isometric means “equal measure”

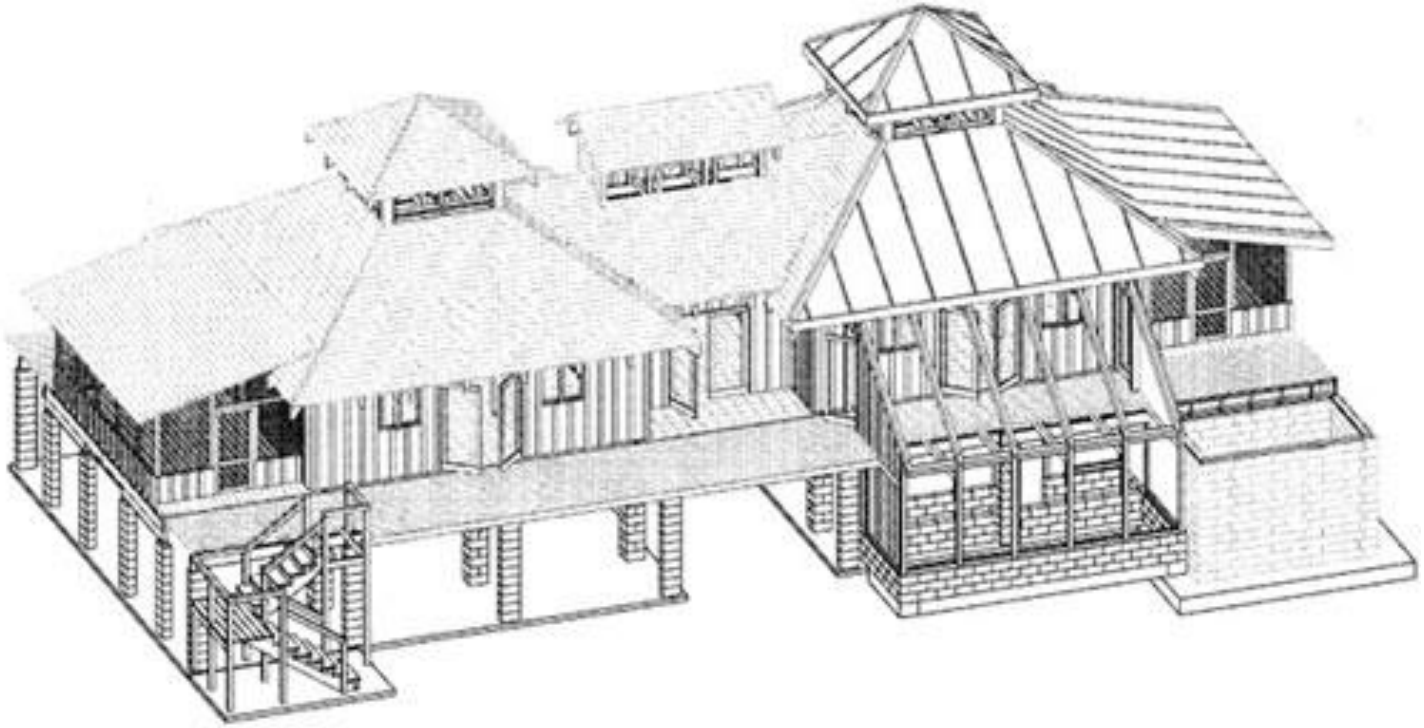

A house depicted isometrically using AutoCAD➔

Useful for blueprints and design plans

Think of the cube:

- Equal side faces
- Equal corner angles (120°)
- Triangle-dot paper: dots are 120° from each other

TeachEngineering.org – Free STEM Curriculum for K-12

Coded Plans

Once all partners' **eyes are closed**, click the mouse or keyboard to reveal the image…

↑ Describe this image for your non-seeing partner to draw

Click to reveal the solution

TeachEngineering.org – Free STEM Curriculum for K-12

Isometric Views

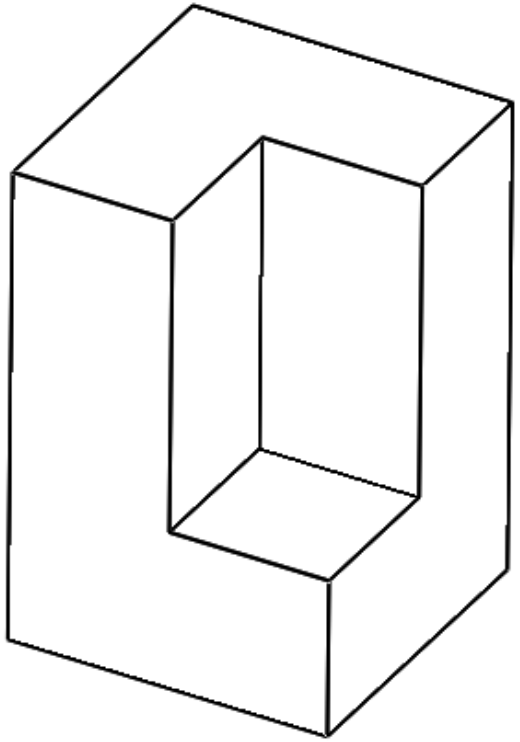

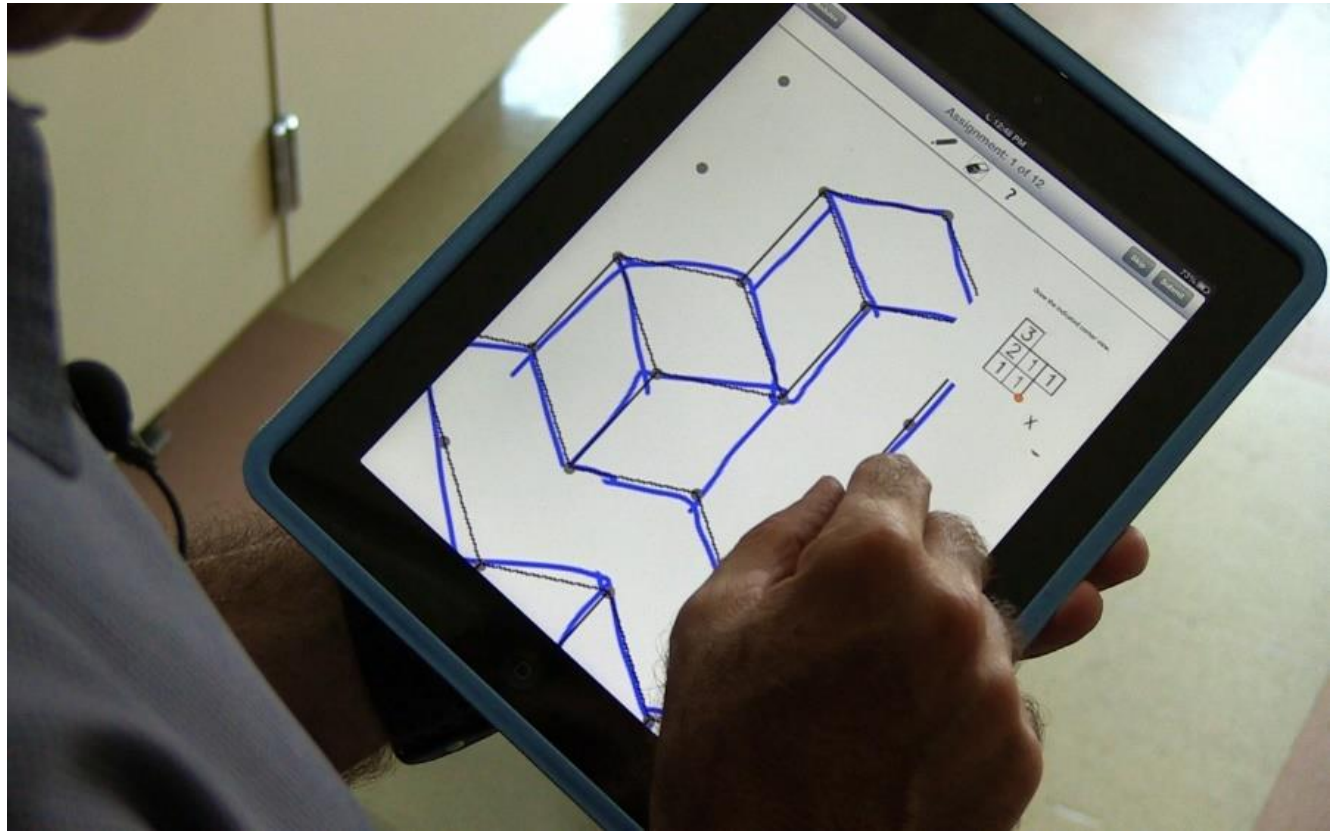

Tips:

- Define your axes on the object and isometric paper
- Align paper in “landscape” orientation
- Only draw lines where there are edges

TeachEngineering.org – Free STEM Curriculum for K-12

Isometric Views

Click mouse/keyboard to reveal

Click to reveal

Click to reveal

TeachEngineering.org – Free STEM Curriculum for K-12

Coded Plans > to Isometric Views

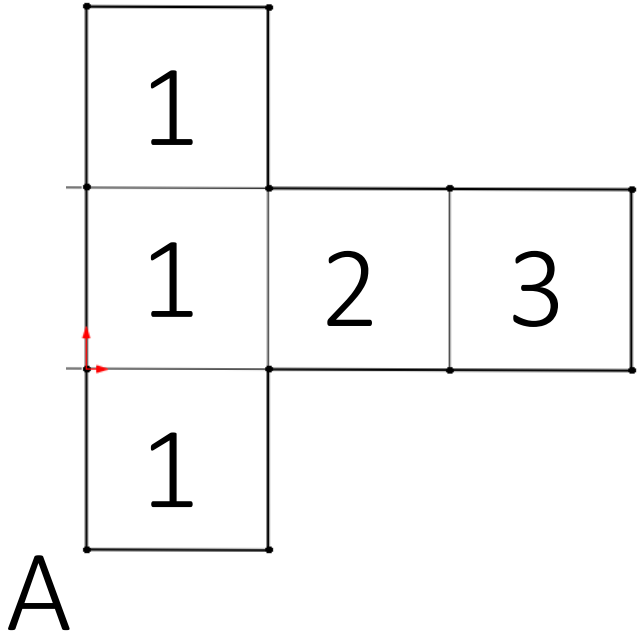

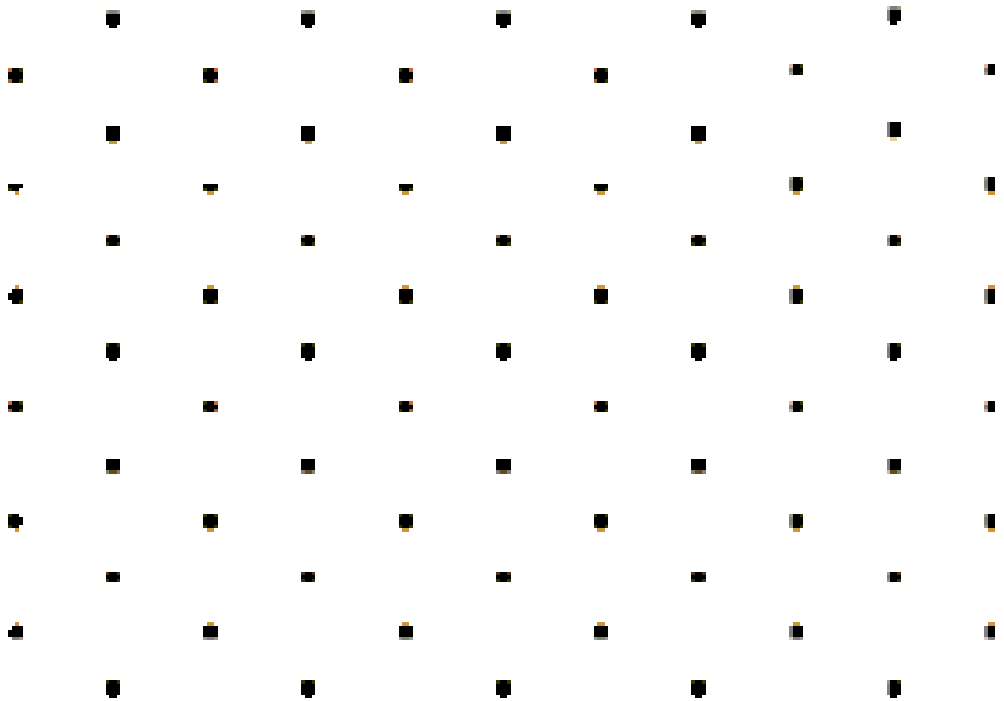

Tips:

- Define your axes on a coded plan and isometric paper
- Start drawing from perspective

TeachEngineering.org – Free STEM Curriculum for K-12

Coded Plans to Isometric Views

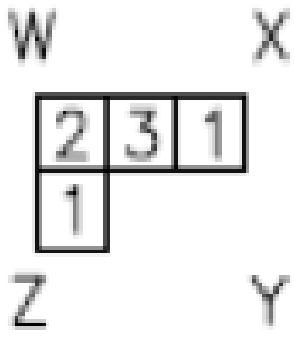

Click mouse/keyboard to reveal the possible solutions

TeachEngineering.org – Free STEM Curriculum for K-12

Isometric Views: Extra Credit

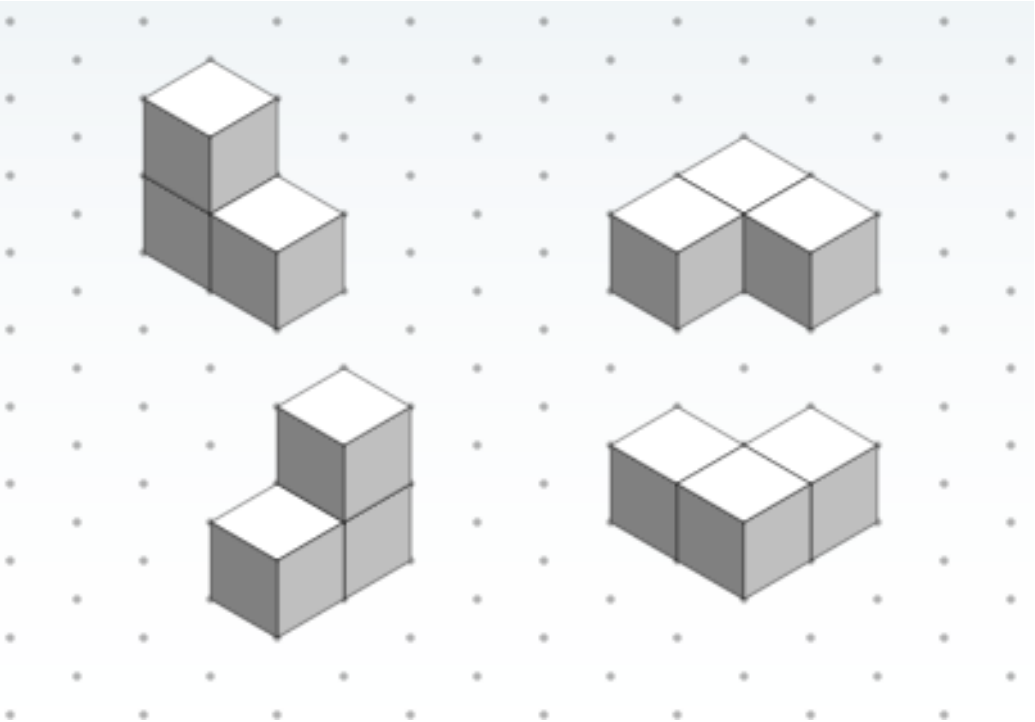

4 views of the same multi-cube object

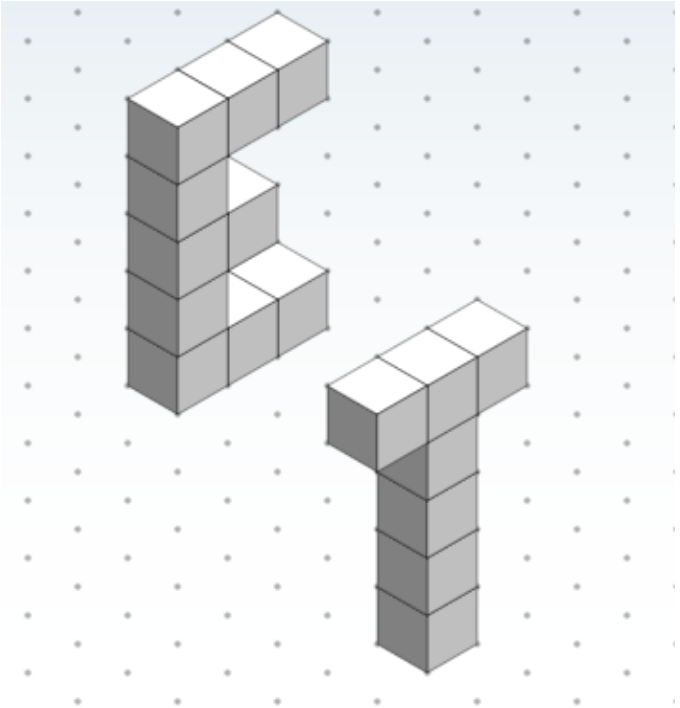

Two capital letters drawn isometrically

TeachEngineering.org – Free STEM Curriculum for K-12

Activity 2:

Seeing All Sides: Orthographic Drawings

TeachEngineering.org – Free STEM Curriculum for K-12

Orthographic Drawings

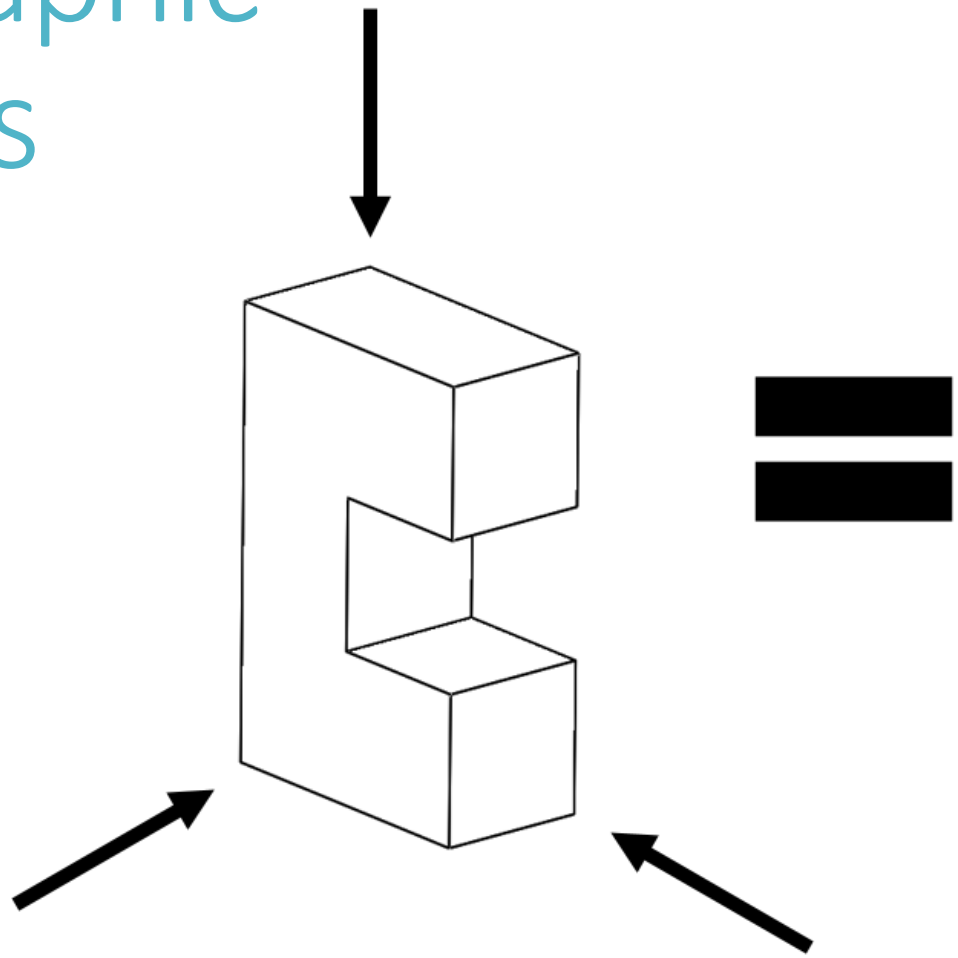

Click to reveal

TeachEngineering.org – Free STEM Curriculum for K-12

What are the three main orthographic views of an object?

Orthographic Drawings

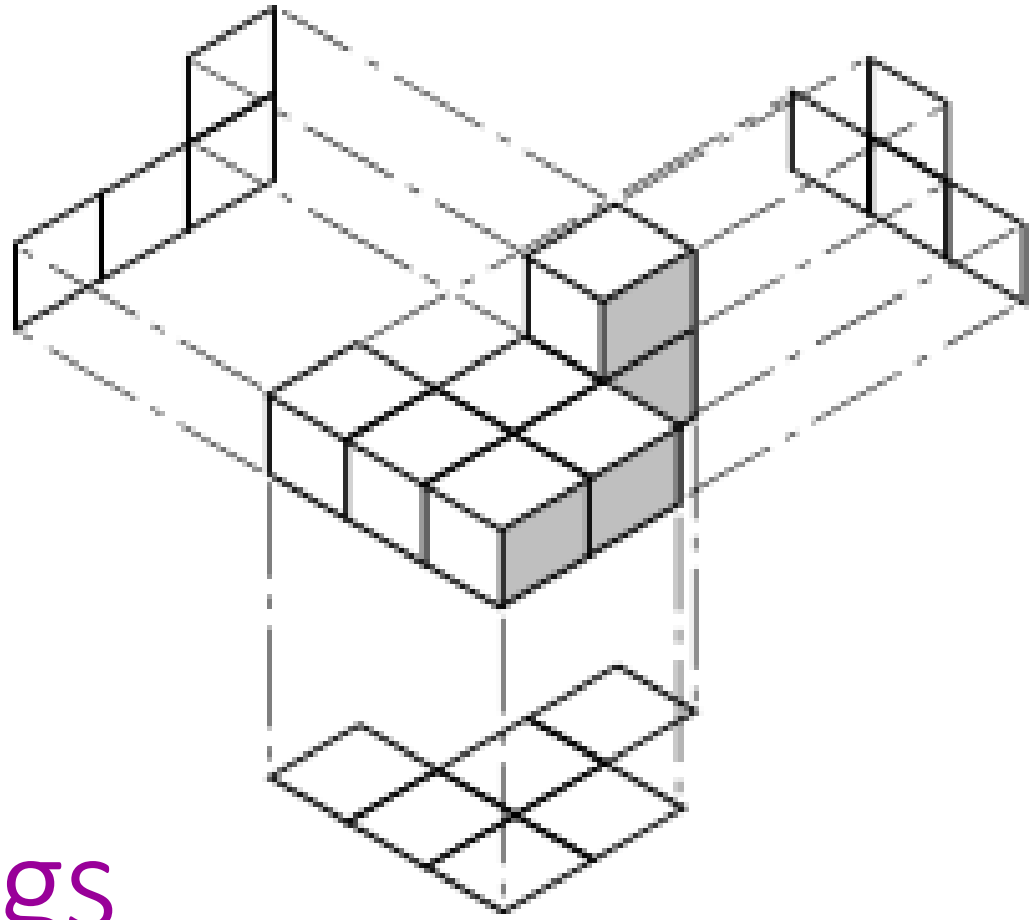

Also called:
“multiview” drawings

TeachEngineering.org – Free STEM Curriculum for K-12

Orthographic Drawings

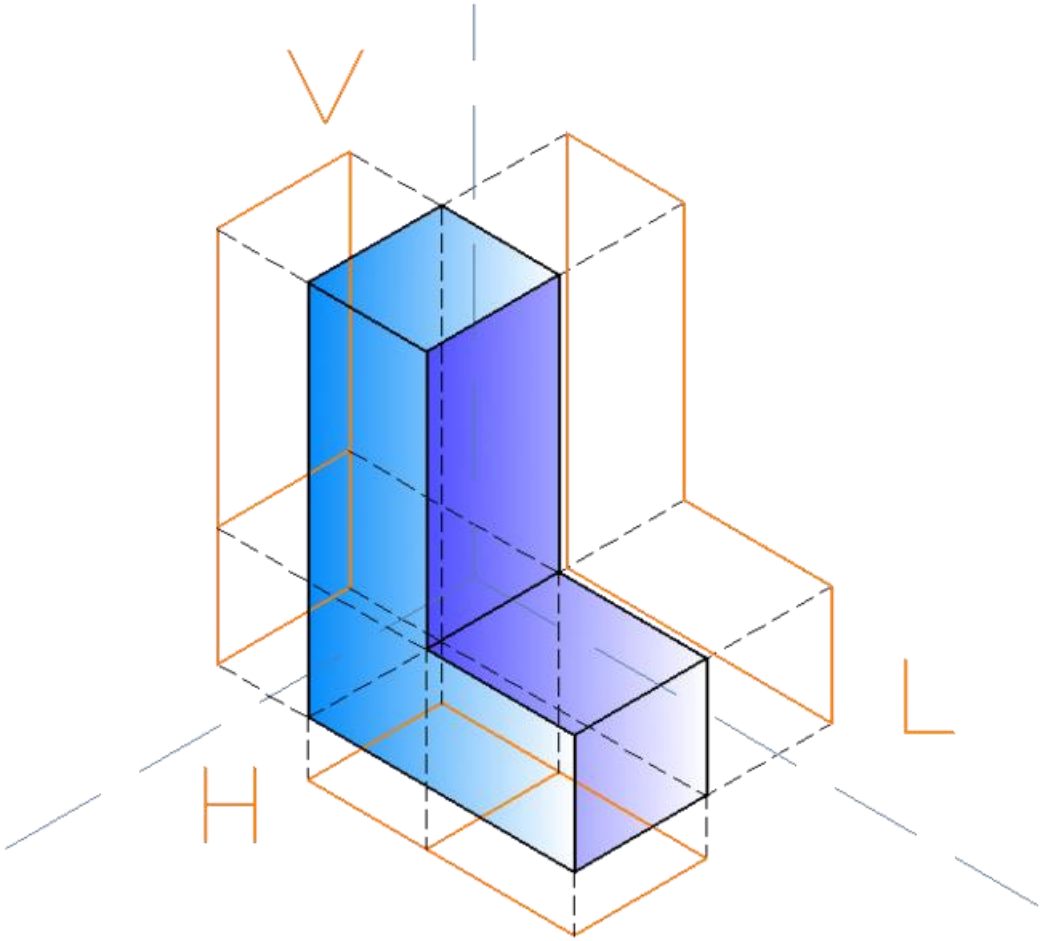

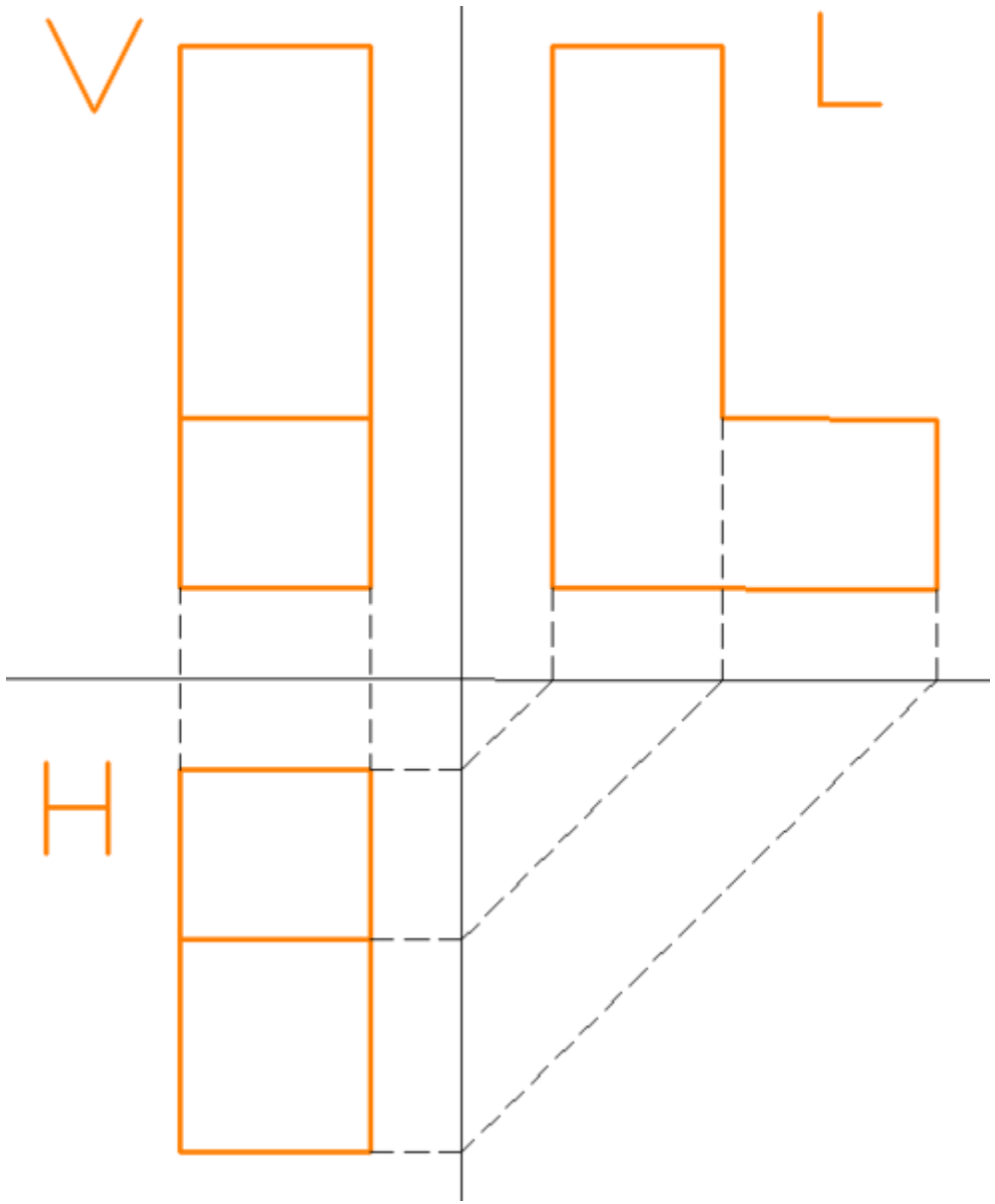

TeachEngineering.org – Free STEM Curriculum for K-12

Orthographic Drawings

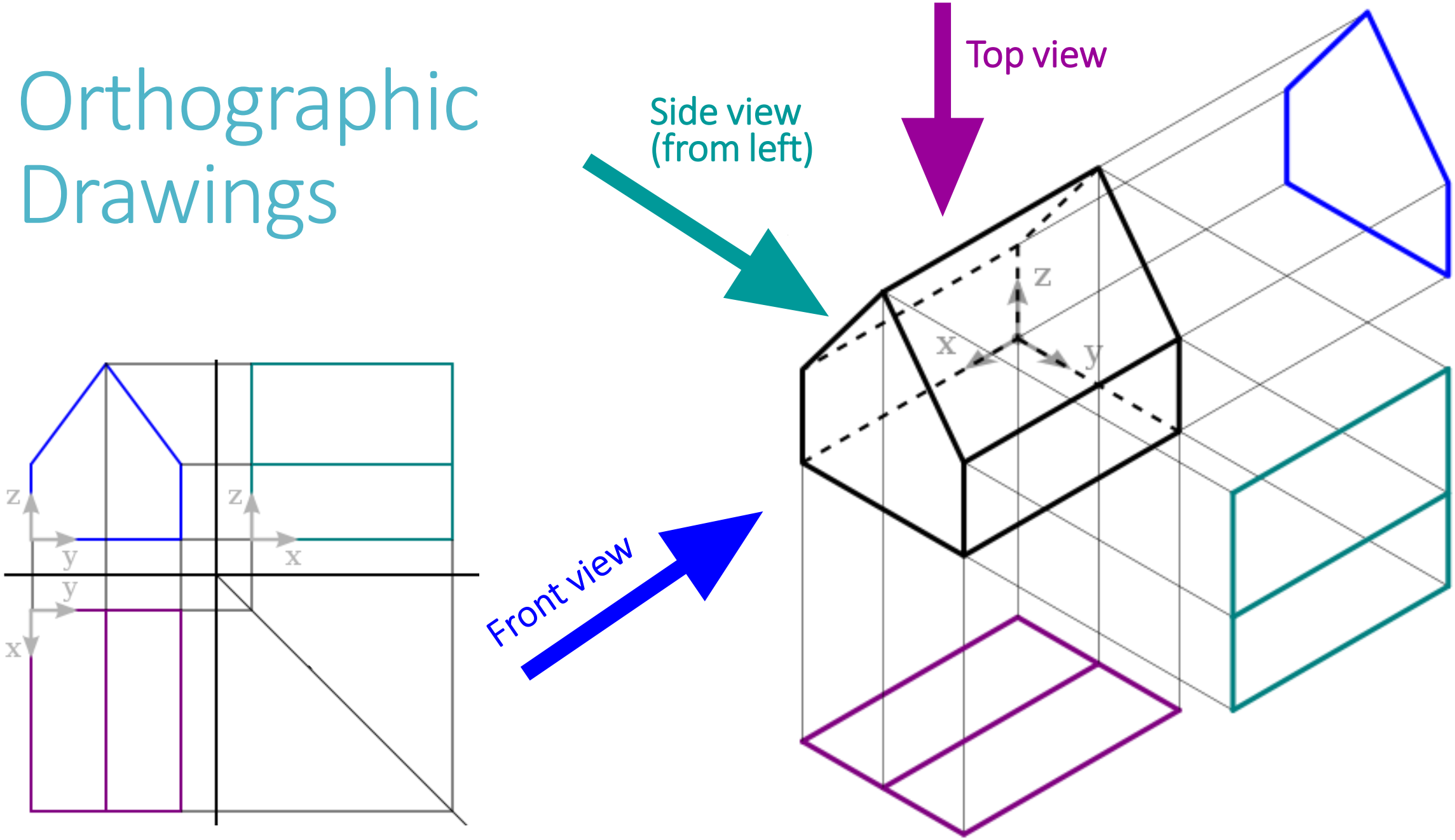

TeachEngineering.org – Free STEM Curriculum for K-12

Orthographic Drawings

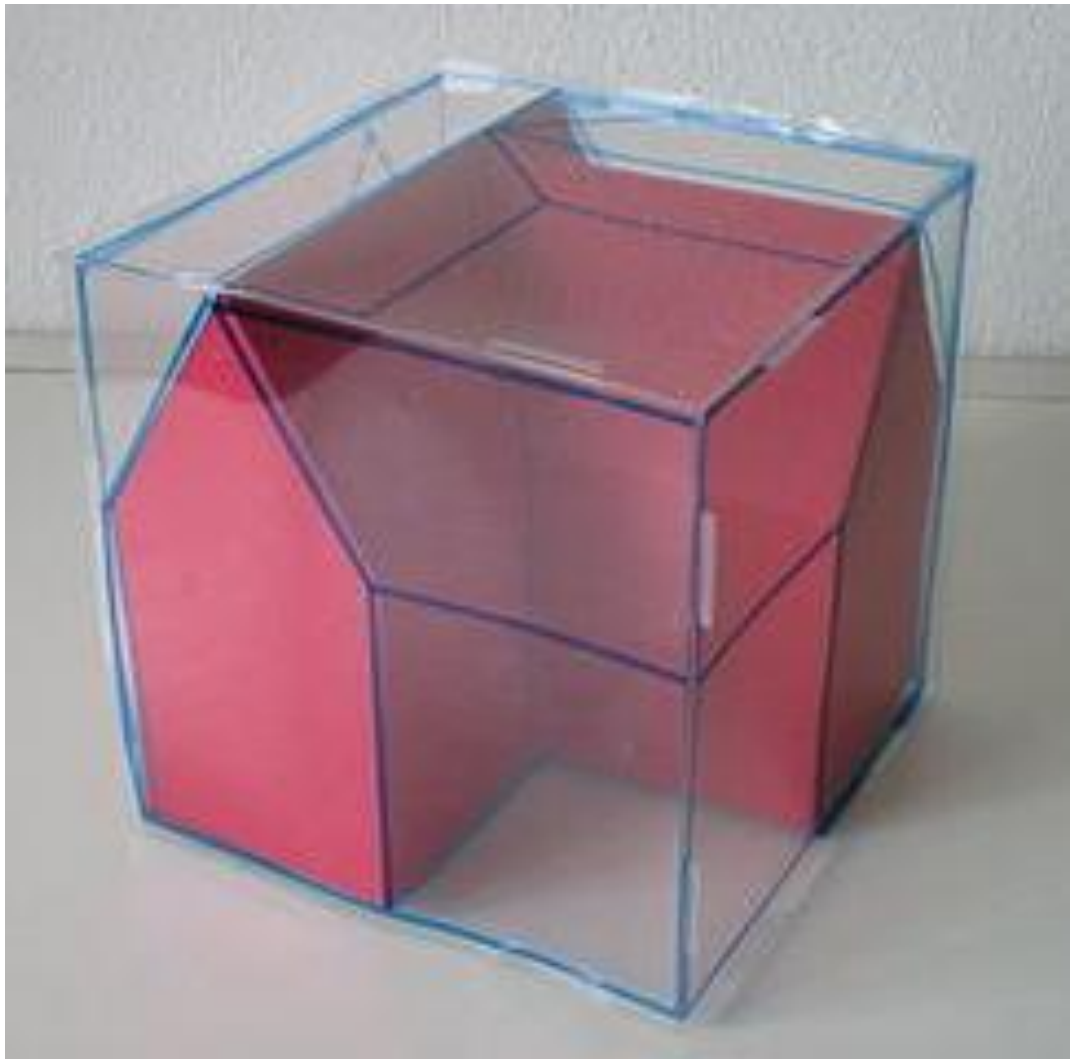

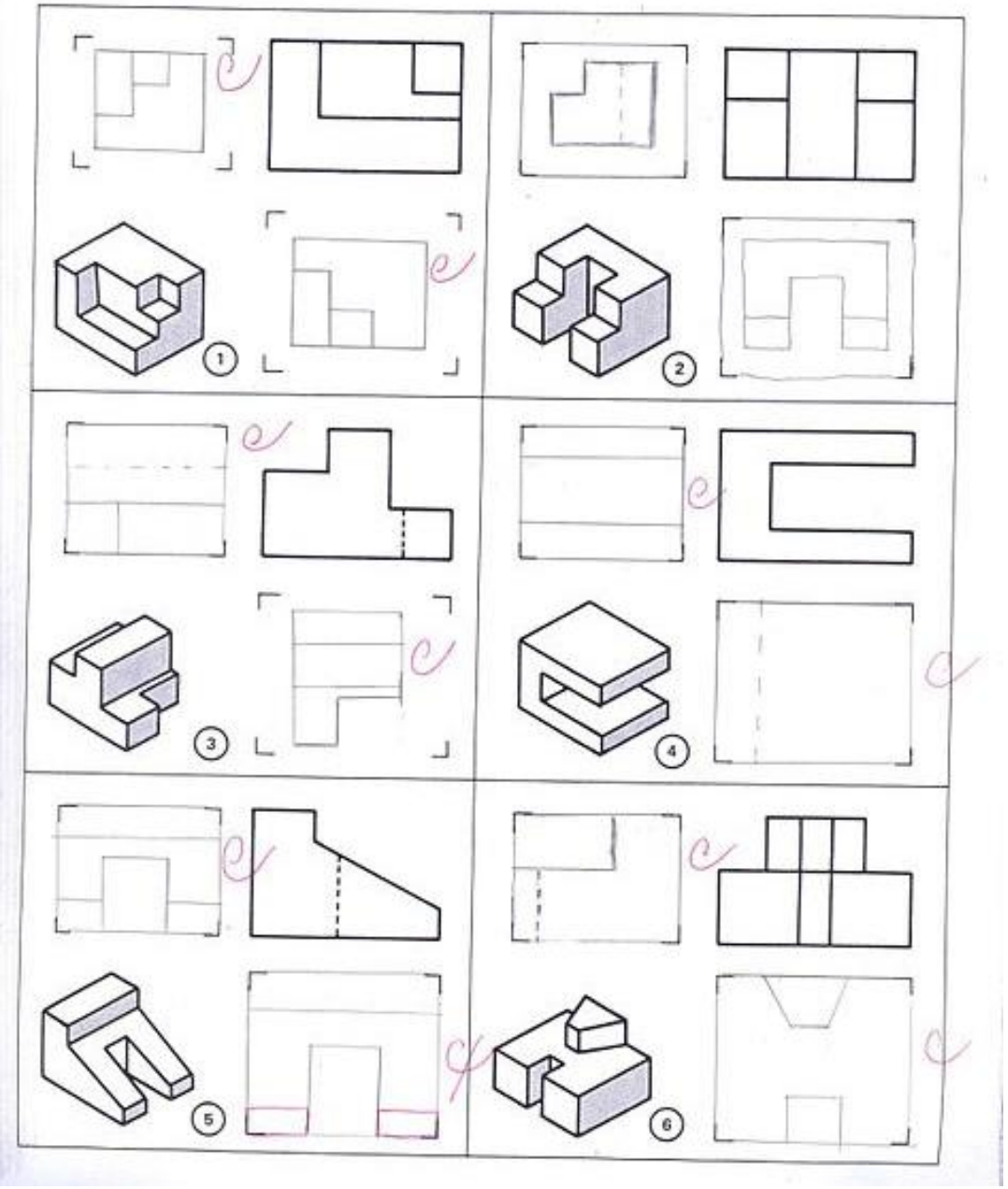

TeachEngineering.org – Free STEM Curriculum for K-12

Orthographic Drawings

Engineering examples

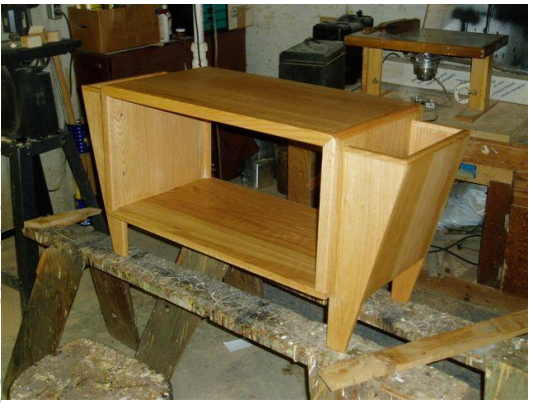

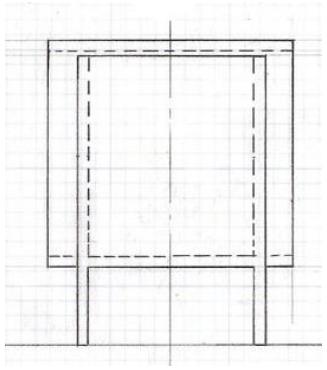

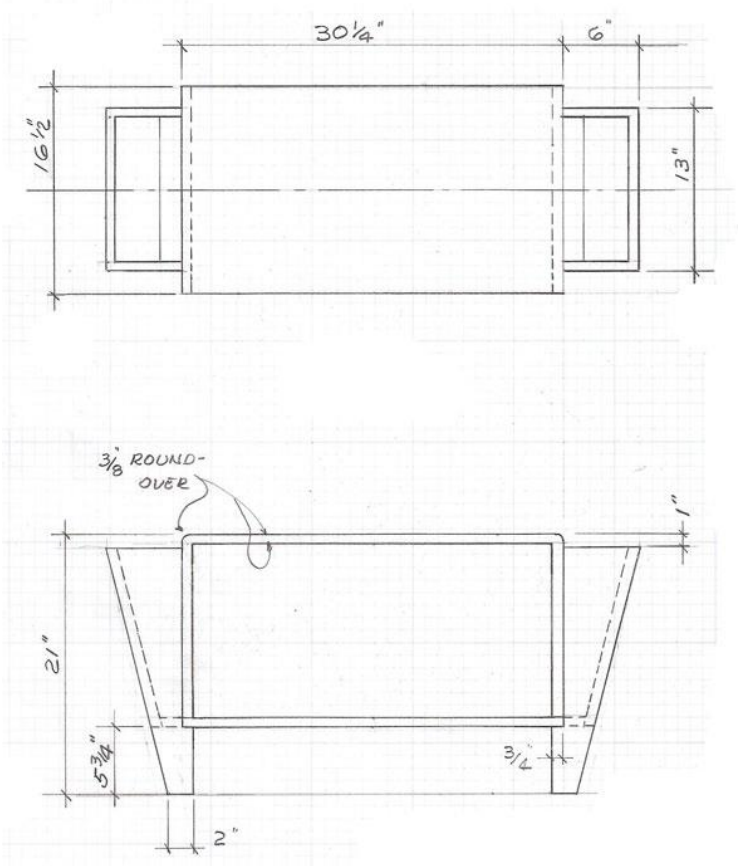

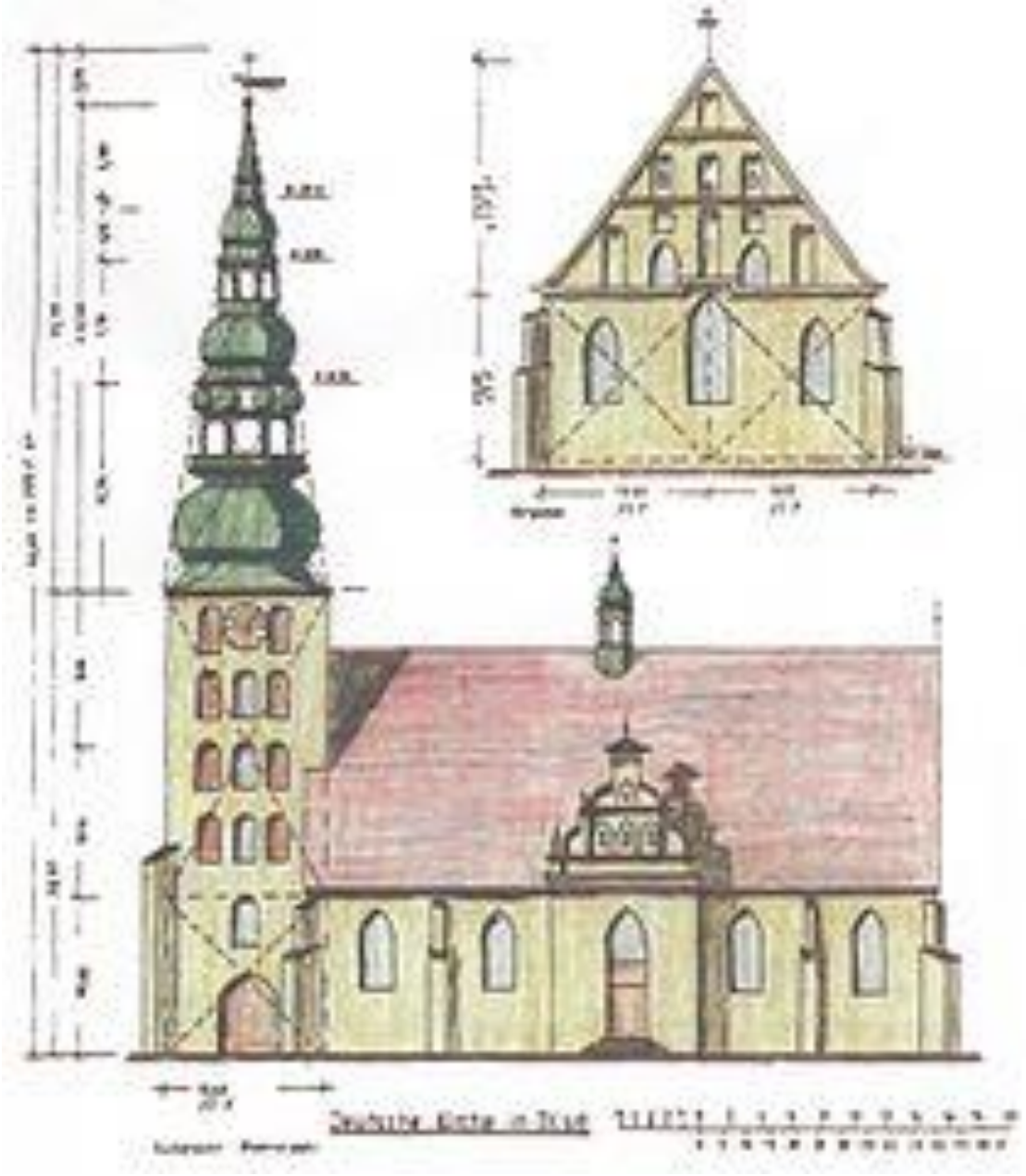

TeachEngineering.org – Free STEM Curriculum for K-12

Orthographic Drawings

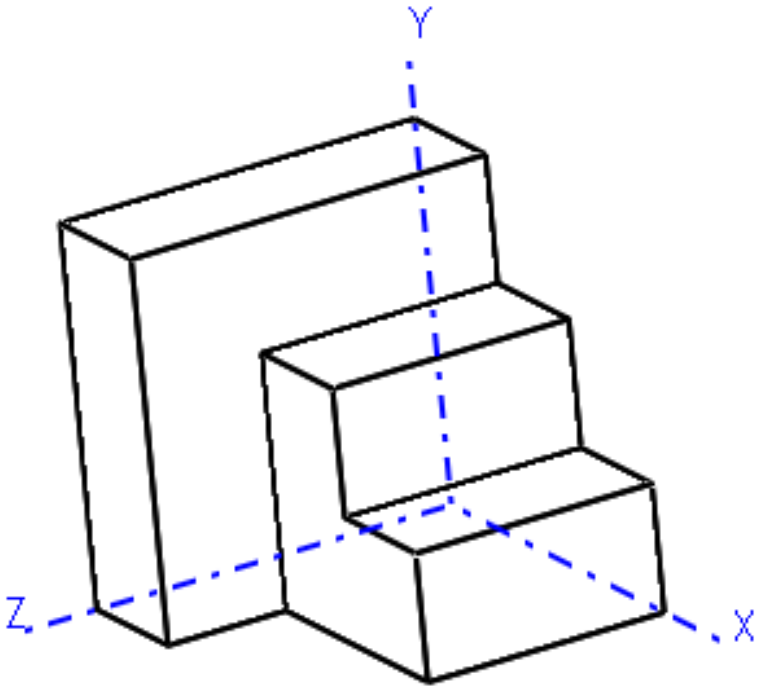

Tips:

- Draw views in order (top → front → side)
- Draw lines where there are edges (changes in plane)
- Use dotted lines to show hidden edges
- Solid lines trump dotted lines

TeachEngineering.org – Free STEM Curriculum for K-12

Orthographic Drawings

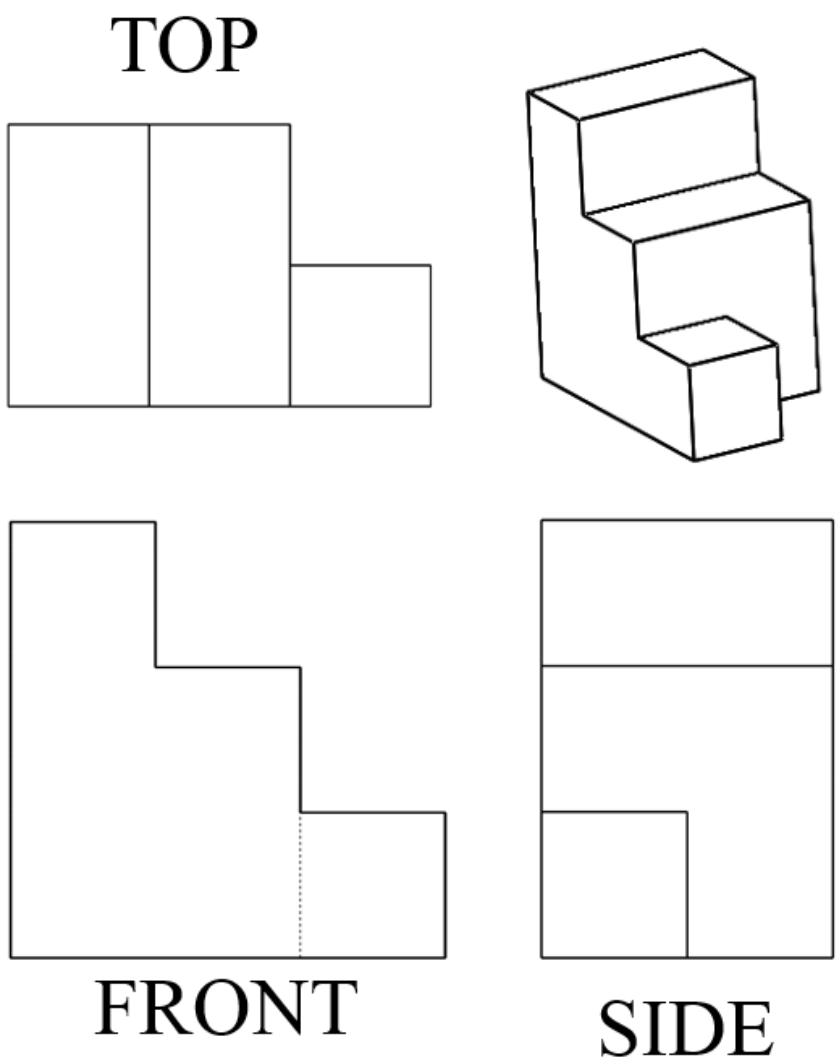

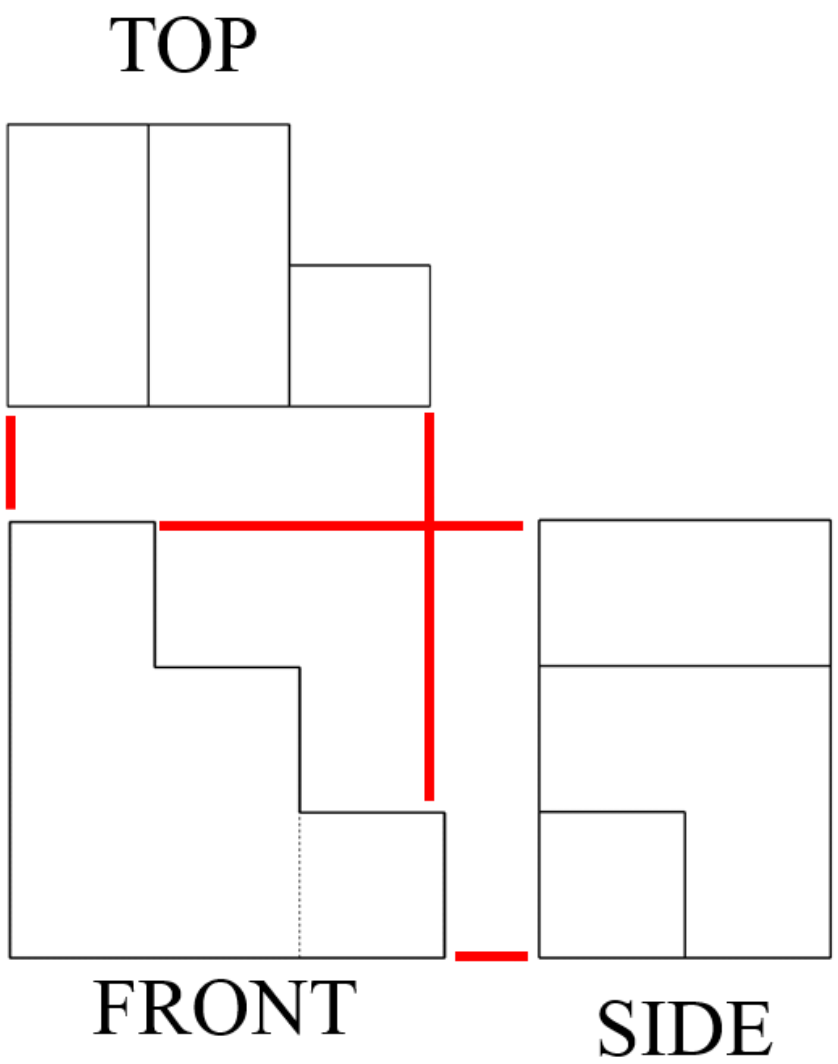

TeachEngineering.org – Free STEM Curriculum for K-12

ACTIVITY 3:

Let’s Take a Spin: One-Axis Rotations

TeachEngineering.org – Free STEM Curriculum for K-12

One-Axis Rotations

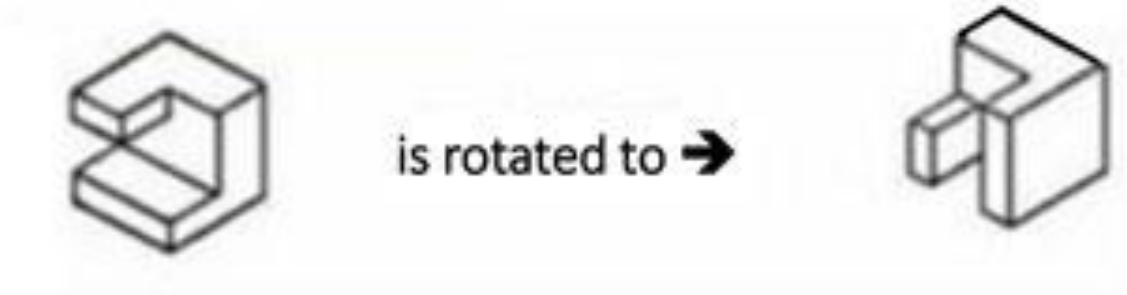

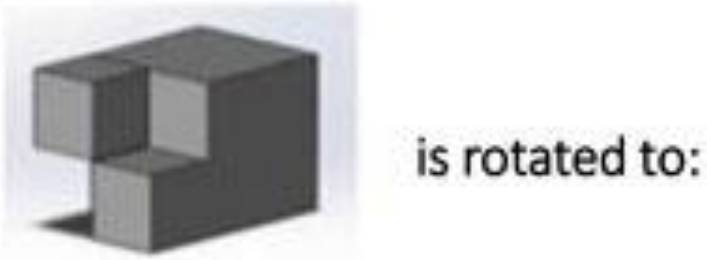

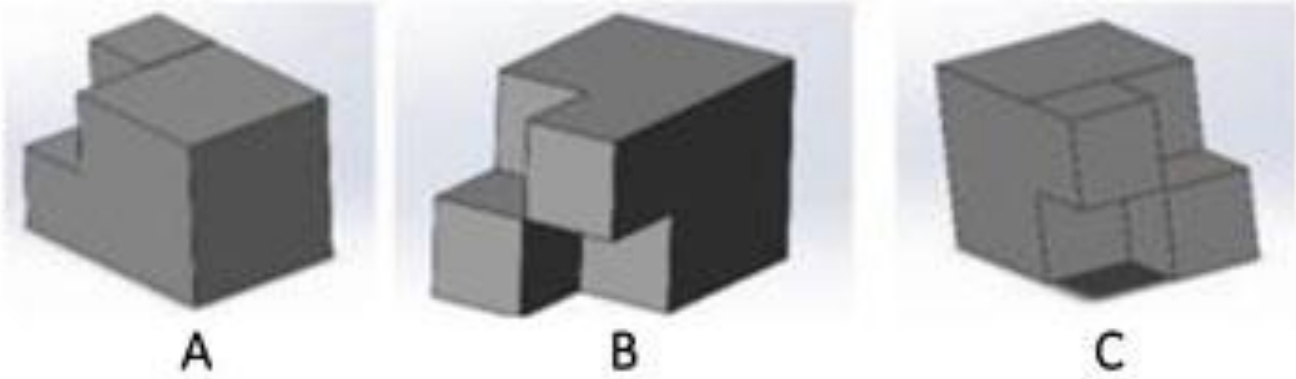

Can you find the rotation of the gray object that is analogous to the rotation of the white object?

TeachEngineering.org – Free STEM Curriculum for K-12

One-Axis Rotations

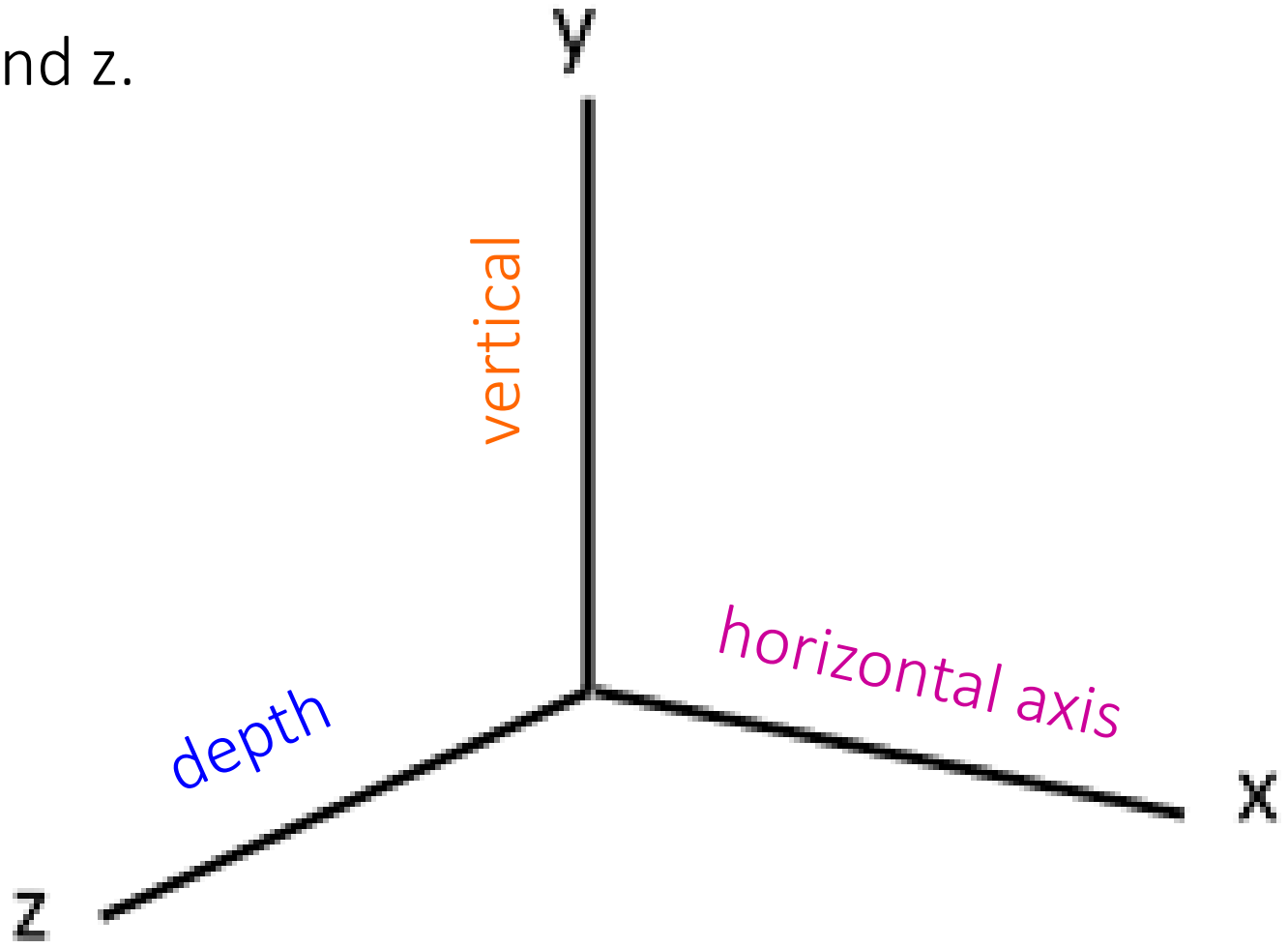

Three positive axes, x, y and z.

X = horizontal axis

Y = vertical axis

Z = axis coming towards us

TeachEngineering.org – Free STEM Curriculum for K-12

One-Axis Rotations

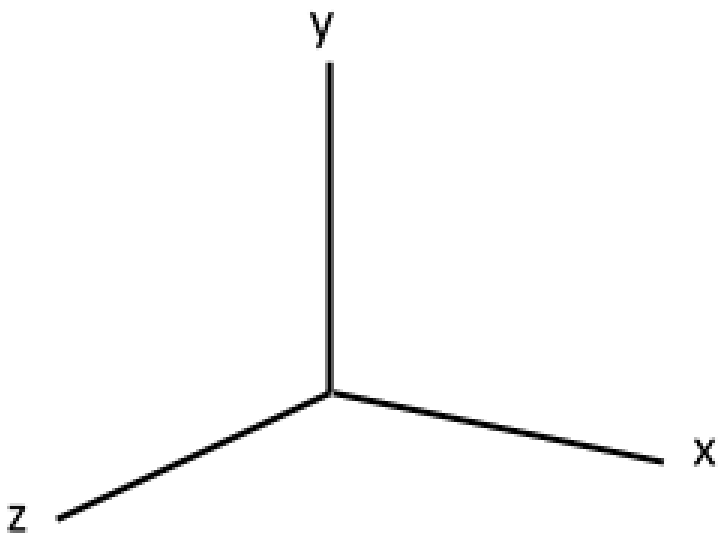

How to do the right-hand rule

- Point your thumb parallel to the axis you are rotating about and curve your fingers naturally towards the palm of your hand

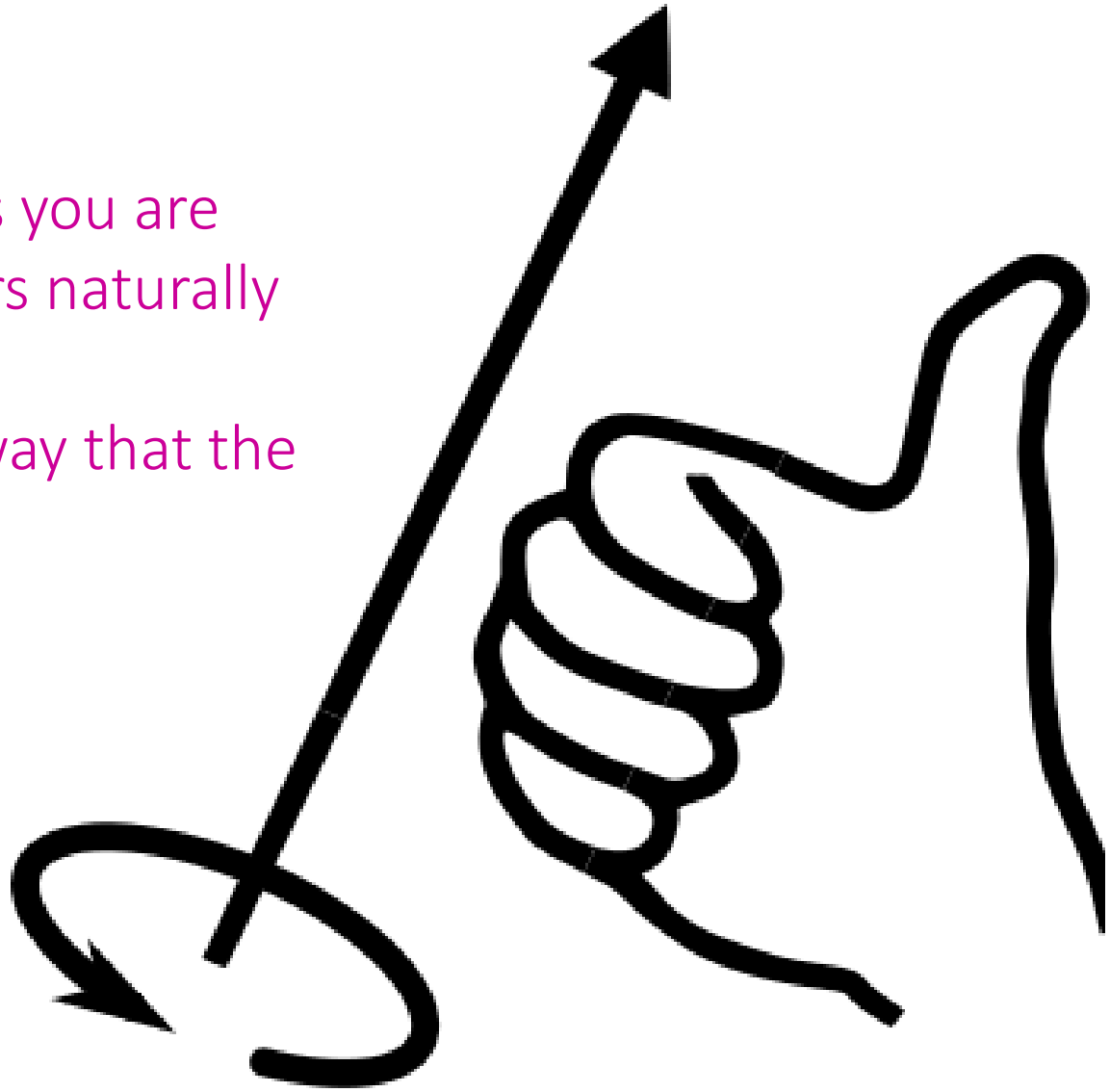

- Your fingers will move in the same way that the object will move

TeachEngineering.org – Free STEM Curriculum for K-12

One-Axis Rotations

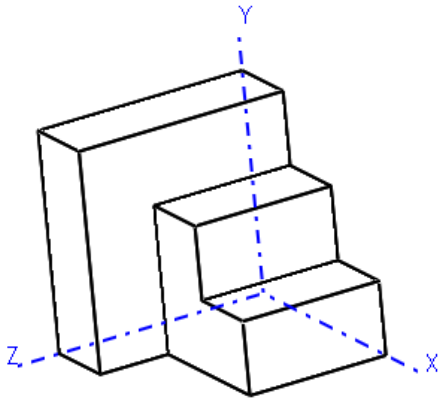

original object position

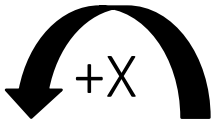

Tips:

- Right-hand rule!
- Clockwise = negative rotation; counter-clockwise = positive rotation
- 90°, **180°, 270° rotations only**
- Think of a **"flag around a flagpole"**

TeachEngineering.org – Free STEM Curriculum for K-12

ACTIVITY 4:

New Perspectives: Two-Axis Rotations

TeachEngineering.org – Free STEM Curriculum for K-12

Two-Axis Rotations

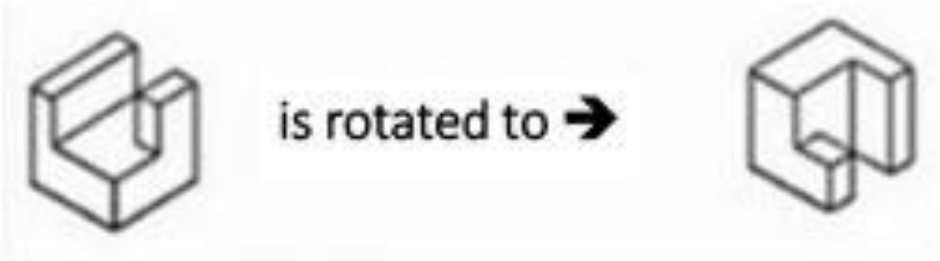

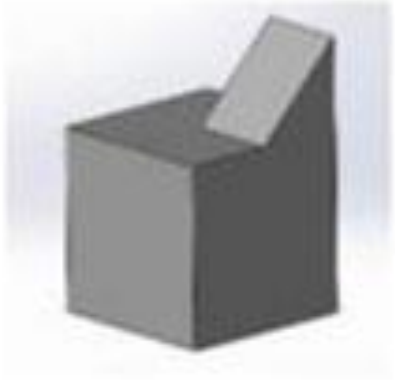

Can you find the rotation of the gray object that is analogous to the rotation of the white object?

is rotated to:

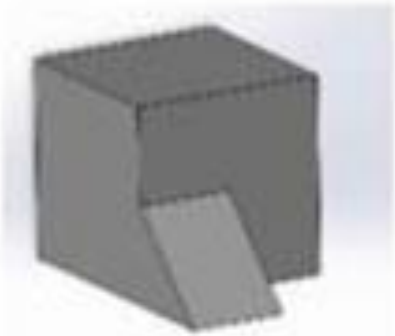

A

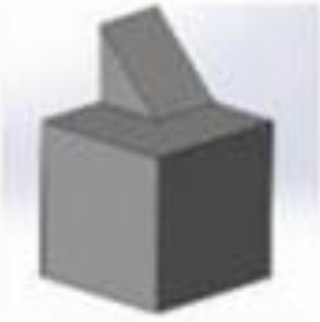

B

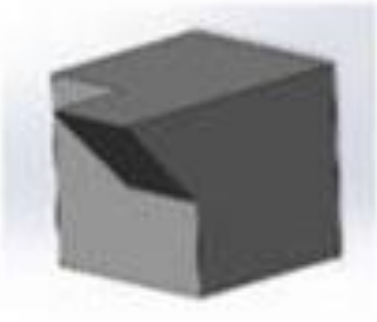

C

TeachEngineering.org – Free STEM Curriculum for K-12

Two-Axis Rotations

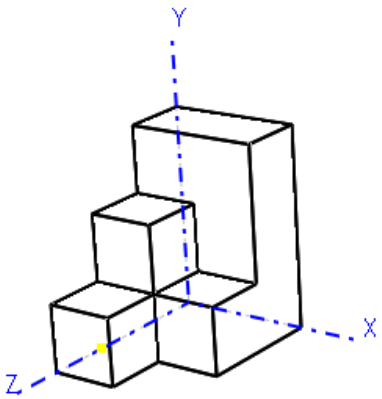

original object position

Tips:

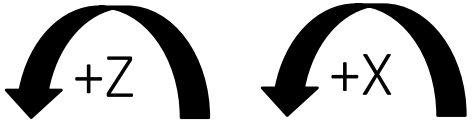

- Use the right-hand rule!
- Clockwise = negative rotation
- Counter-clockwise = positive rotation

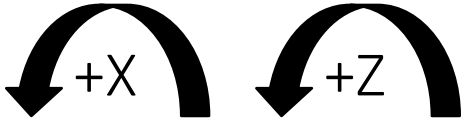

- Two-axis rotation is NOT commutative (order matters!)

TeachEngineering.org – Free STEM Curriculum for K-12

Write a Rule Approach

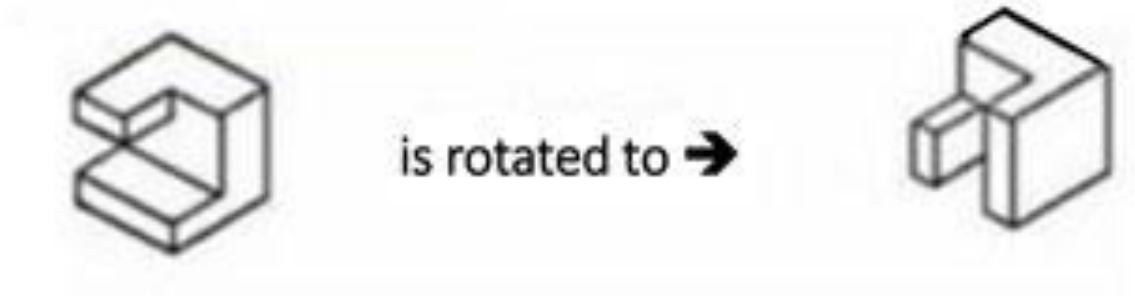

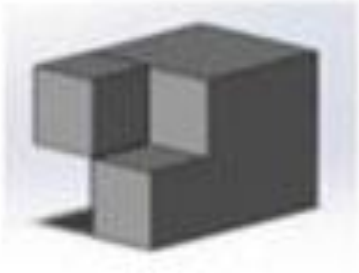

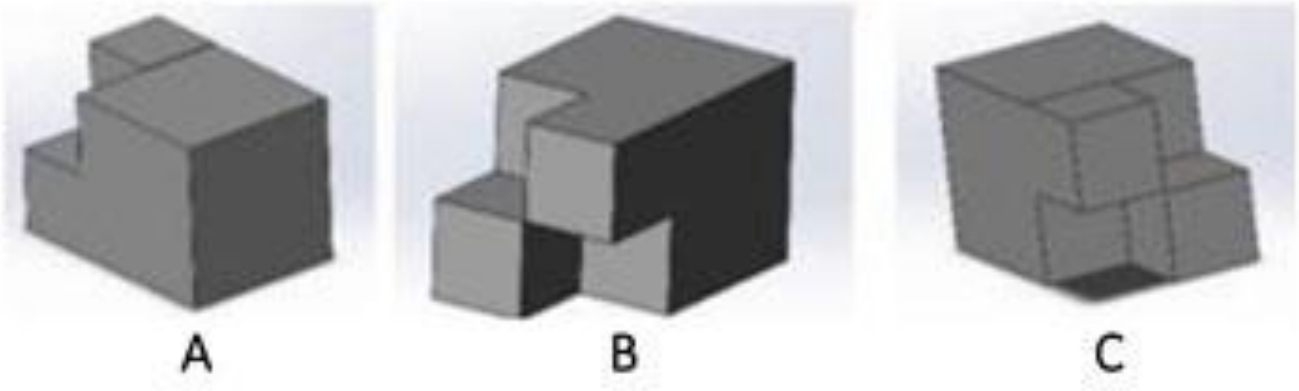

1. Pick a side
2. Find the same side after rotation
3. Write a “rule”!
4. Pick the same side on a new object
5. Follow your rule
6. Compare to answers

TeachEngineering.org – Free STEM Curriculum for K-12