Names: _____ Date: _____ Class: _____

Building an Electric Circuit to Convert the Sensor Resistance into a Usable Voltage INSTRUCTIONS

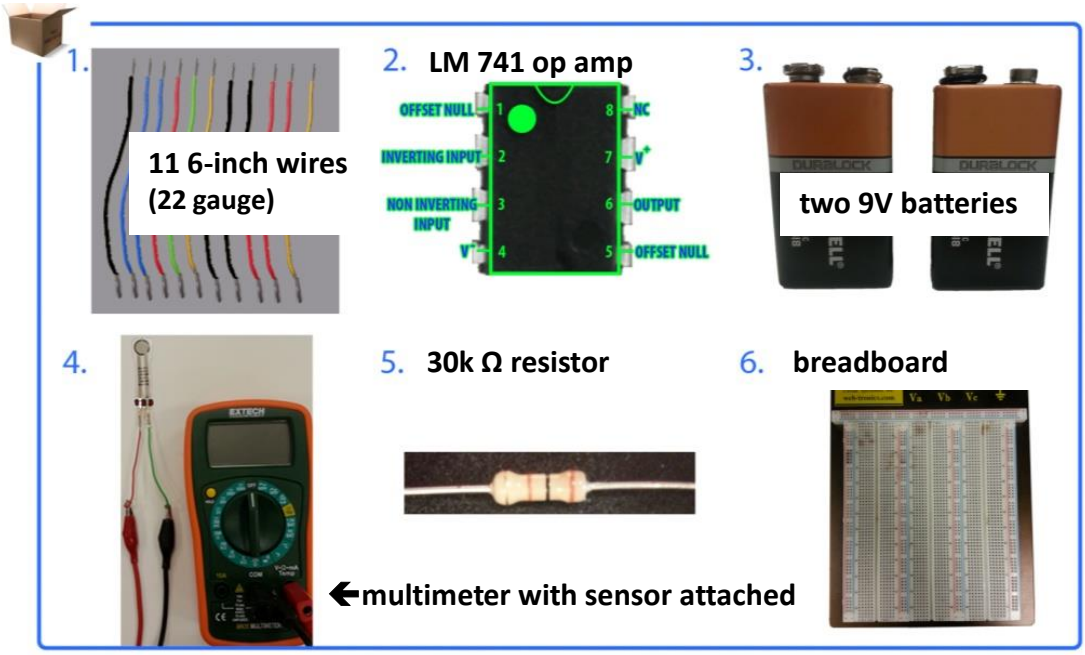

Use this instruction manual to help you build an electric circuit to convert the sensor resistance into a usable voltage. The goal is to determine the relationships between applied force and sensor voltage output. Make sure you have the following items:

1. **Breadboard Basics**
   A. Letters on the breadboard are used to identify vertical columns.
   B. Numbers on the breadboard are used to identify horizontal rows.

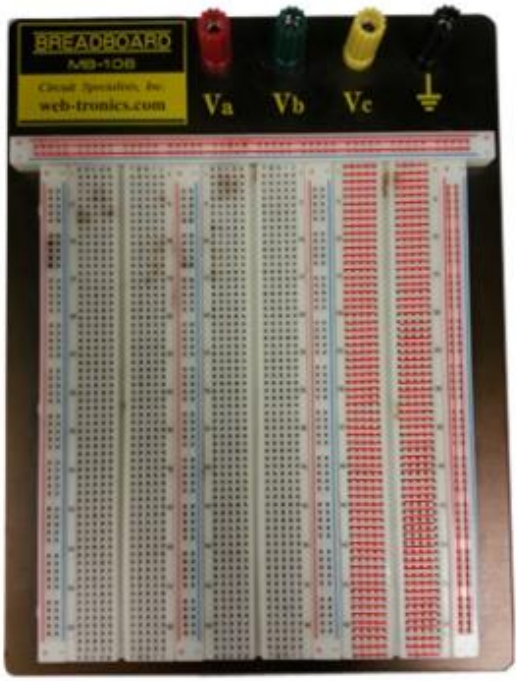

Figure 1

   C. The red lines in Figure 1 show how vertical columns and horizontal rows are internally connected.
   D. When you connect a power source to a set of vertical columns, you can access voltage (+) and ground (-) from that set of vertically holes.

Names: _____ Date: _____ Class: _____

2. Operational Amplifier (Op Amp) Basics

A. The main purpose of this integrated circuit is to amplify a weak signal.

B. It usually has two inputs (inverting input [2], non-inverting input [3]), and one output (6).

C. It has a wide range of functions: inverting amplifier, non-inverting amplifier, differential amplifier, voltage follower, summing amplifier, instrumentation amplifier.

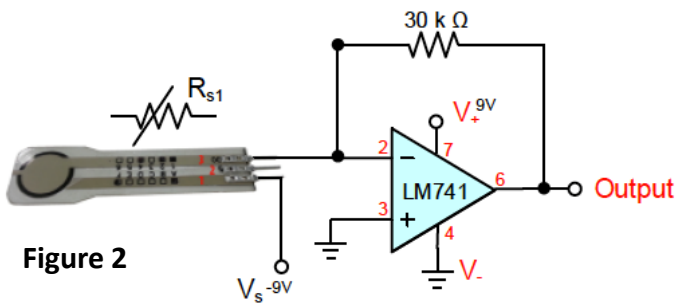

Figure 2

D. In our circuit, we will use it as a non-inverting amplifier. See the Figure 2 schematic.

3. Resistor Basics

A. As the name implies, a resistor is used in a circuit to create resistance to an electrical current. It limits the current passing through it.

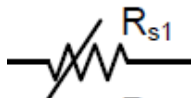

Figure 3A

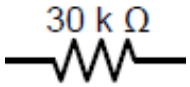

Figure 3B

B. Resistors have variable (Figure 3A) or fixed resistance (Figure 3B). A diagonal line through its symbol denotes that its resistance will vary.

C. The unit of a resistor is ohms (Ω).

4. Op Amp 741 Placement

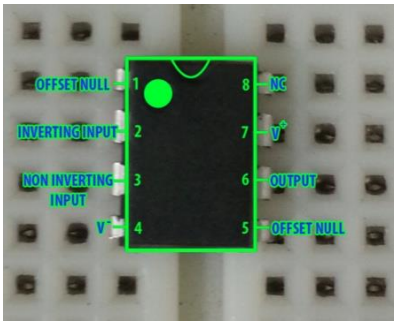

Figure 4A

A. Locate pin 1, which is identified by a circle.

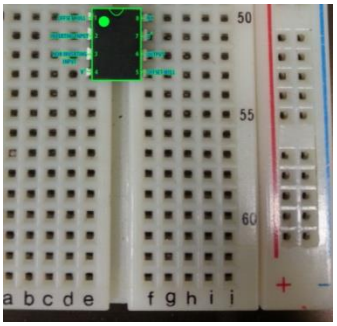

Figure 4B

B. Place your op amp chip center in-between vertical column “e” and “f.”

C. Note: Do NOT place your chip in-between “a-e” or “f-j.”

Names: _____ Date: _____ Class: _____

5.

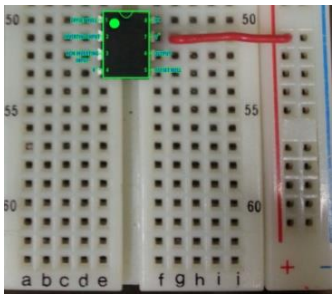

Figure 5A

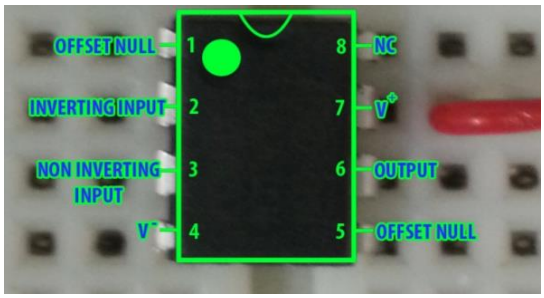

Figure 5B

6. Op Amp 741 – Ground Connection (V+)

Op Amp 741 – Voltage Connection (V+)

Connect a wire from pin 7 to your voltage supply (vertical "+" column). See Figures 5A and 5B.

Connect a wire from pin 4 to your ground supply (vertical "-" column). See Figures 6A and 6B.

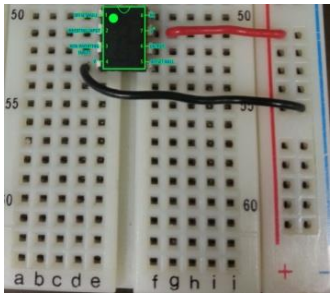

Figure 6A

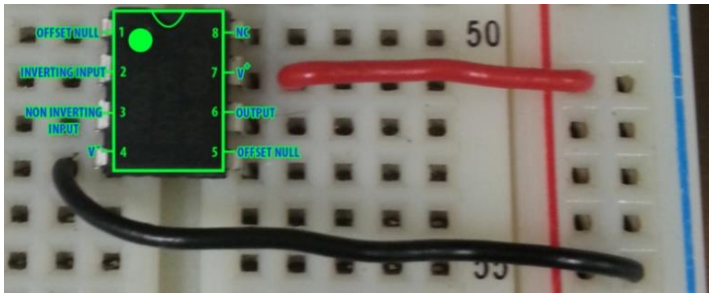

Figure 6B

7. Op Amp 741 – Non-Inverting Input Connection

Use 2 wires to connect from pin 3 to your ground supply (vertical "-" column). See Figures 7A and 7B.

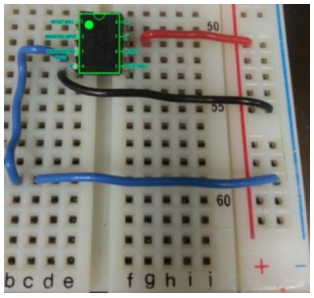

Figure 7A

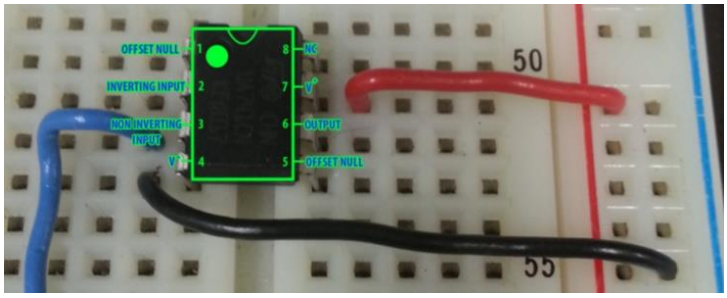

Figure 7B

Names: _____ Date: _____ Class: _____

8. Op Amp 741 – Inverting Input Connection

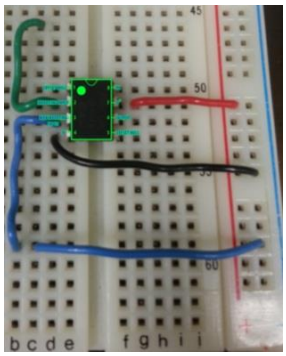

Figure 8A

Connect a wire from pin 2 to any horizontal row above the op amp chip. See Figures 8A and 8B.

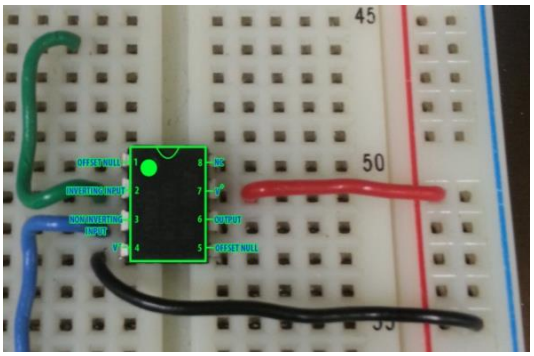

Figure 8B

9. Op Amp 741 – Output Connection

A. Connect a wire from pin 6 to any horizontal row above the op amp chip.

B. You can choose to horizontally align it to an inverting input row from the previous step.

C. See Figures 9A and 9B.

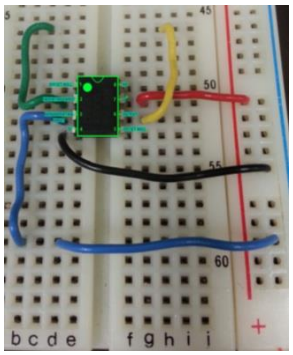

Figure 9A

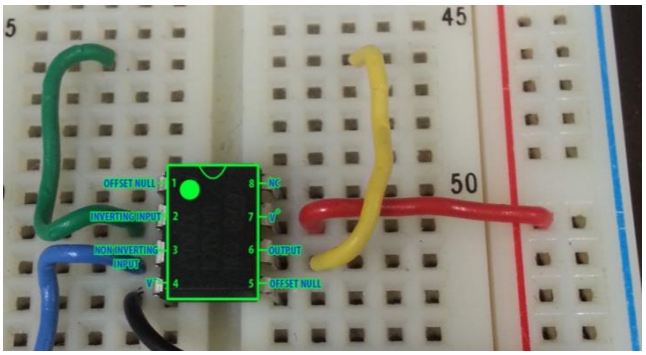

Figure 9B

10. Resistor Connection – 30k Ohms

Place the 30k ohms resistor in-between your inverting input and output connections.
See Figures 10A and 10B.

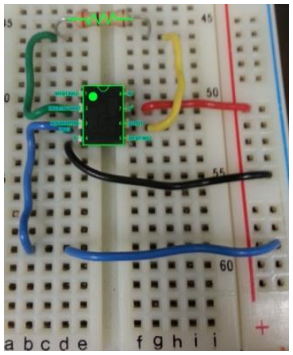

Figure 10A

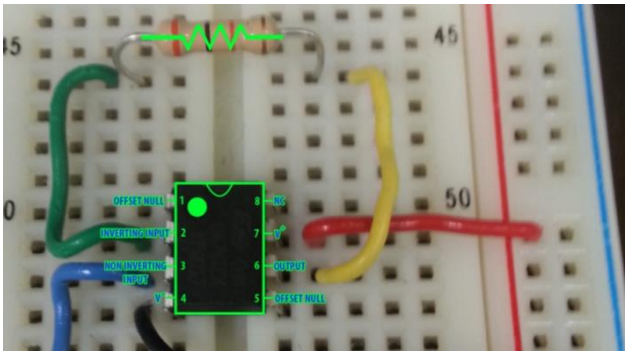

Figure 10B

Names: _____ Date: _____ Class: _____

11. Power Supply – Obtaining +9V and -9V

A. Place the 9V batteries side by side, as shown in Figure 11A.

B. Connect the two 9V batteries in series. To do this, connect the positive terminal of the left battery to the negative terminal of the right battery.

C. Connect the multimeter to verify the output voltage on each side.

D. Figure 11B shows a reading of a negative voltage.

E. NOTE: REMEMBER WHICH SIDE OUTPUTS NEGATIVE and POSITIVE.

F. NOTE: Connecting batteries incorrectly may cause the batteries to overheat!

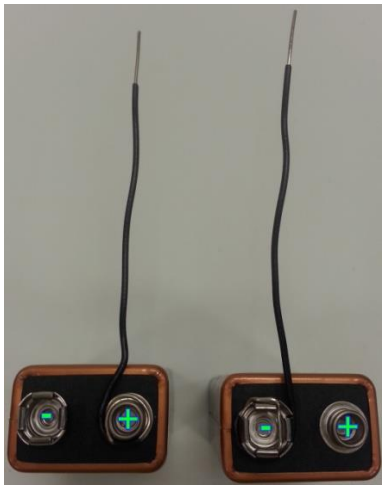

Figure 11A

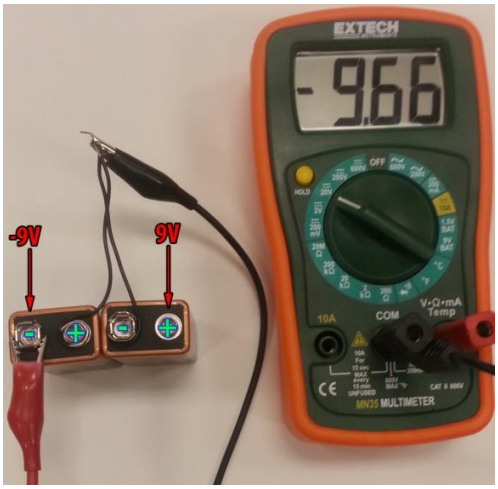

Figure 11B

12. Power Supply – Power Op Amp with +9V

A. Disconnect wires in the previous step.

B. Connect the positive terminal to the positive vertical column on the breadboard.

C. Connect the negative terminal to the negative vertical column on the breadboard.

D. NOTE: Connecting batteries incorrectly may cause the batteries to overheat!

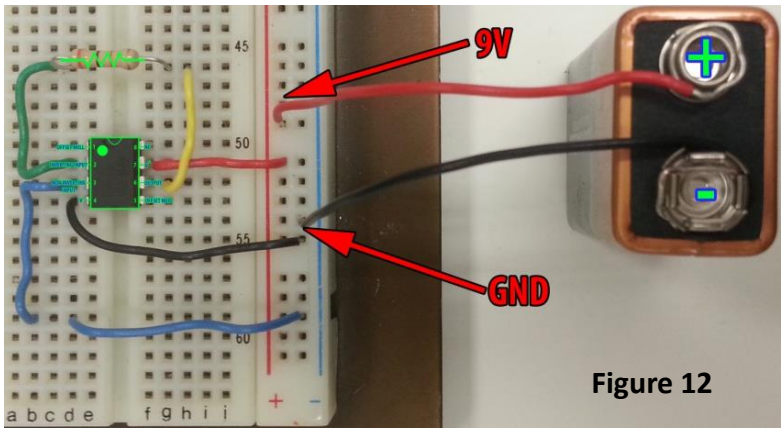

Figure 12

Names: _____ Date: _____ Class: _____

13. Power Supply – Power Sensor with -9V

A. Connect the negative terminal to pin 1 of the FlexiForce sensor.

B. Connect a wire to pin 3 of the FlexiForce sensor

C. NOTE: PIN 2 DOES NOT GET USED!!

D. NOTE: Connecting batteries incorrectly may cause the batteries to overheat!

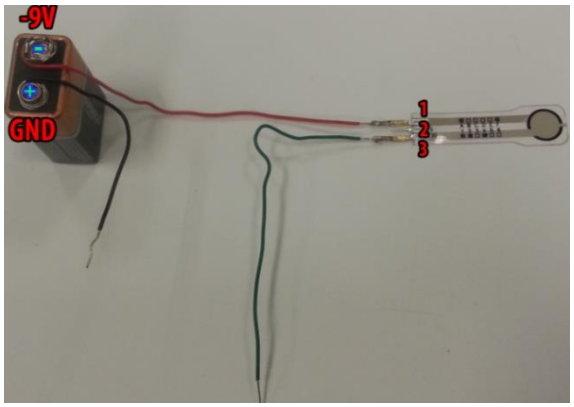

Figure 13A

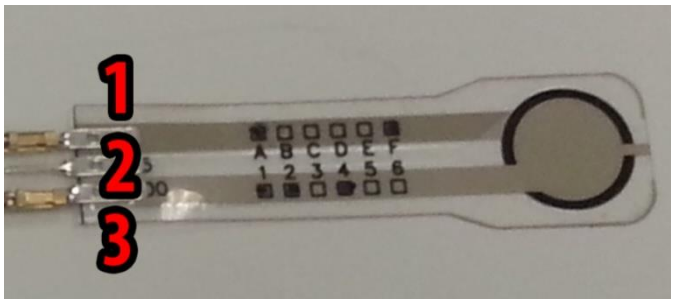

Figure 13B

14. Connect Sensor to Breadboard

A. Connect the positive terminal of the lower battery to the negative vertical column of the breadboard.

B. **Connect pin 3 of the FlexiForce sensor to pin 2 of the op amp.**

C. NOTE: Connecting batteries incorrectly may cause the batteries to overheat!

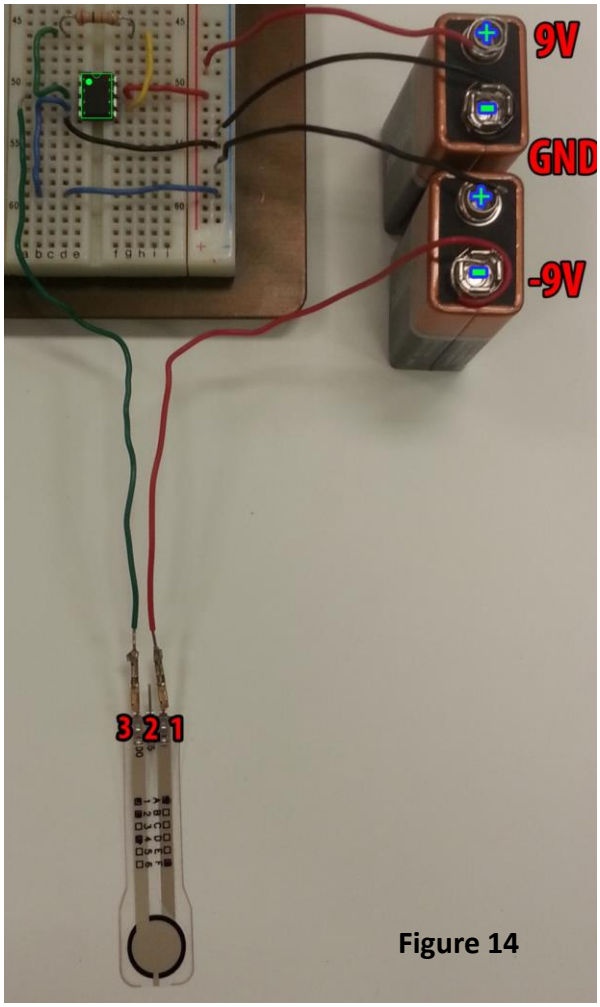

Figure 14