Name: _____ Date: _____ Class: _____

Flashlight Circuit Worksheet

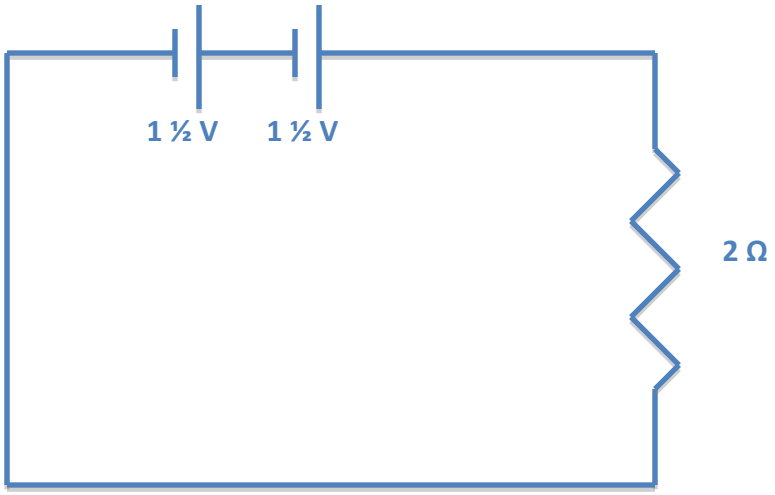

Engineers would draw the flashlight circuit as shown below:

1) What do you think the symbol 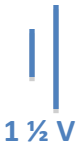 **represents?**

2) What do you think the symobol 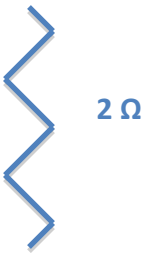 **represents?**

3) How many total volts [V] are in the circuit?