Name: Date: Class:

Flashlight Circuit Worksheet

Engineers would draw the flashlight circuit as shown below:

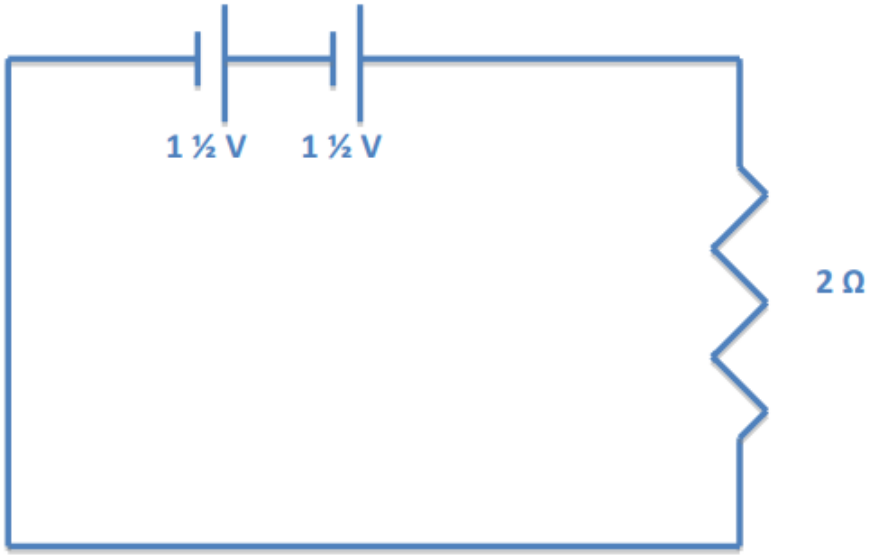

1. What do you think the symbol 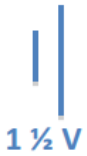

represents?

2. What do you think the symbol 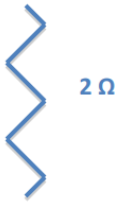

represents?

3. How many total volts [V] are in the circuit?